Date :

1

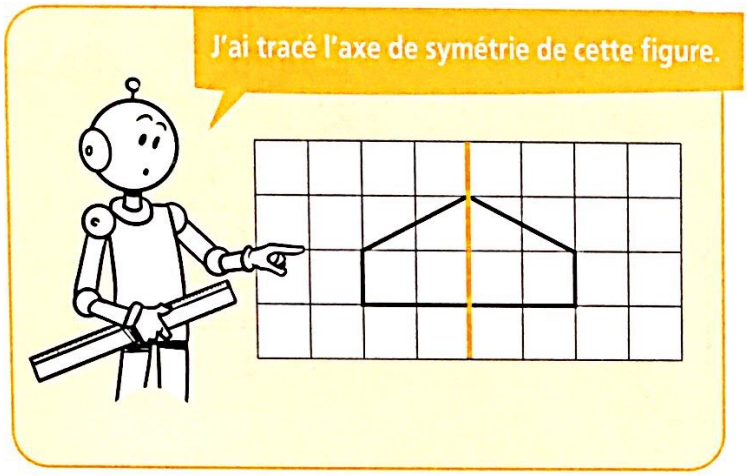

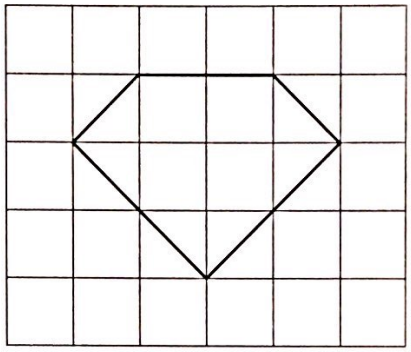

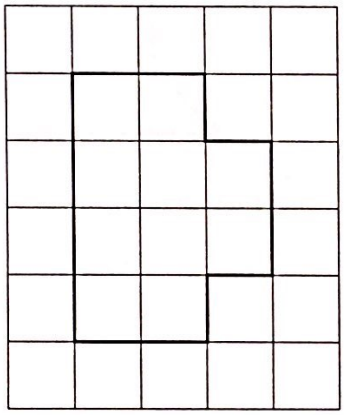

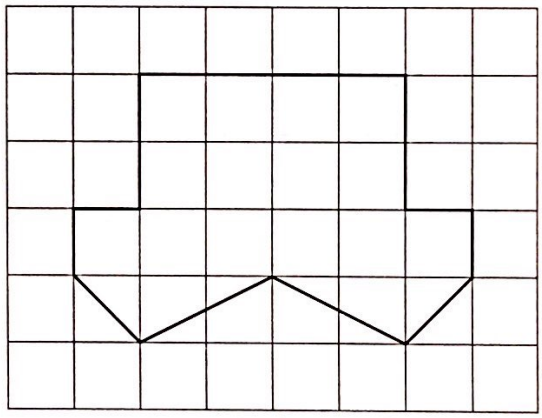

Trace les axes de symétrie.

2

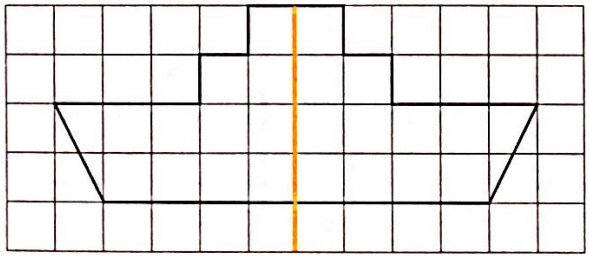

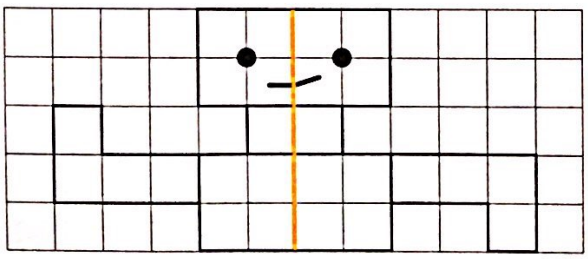

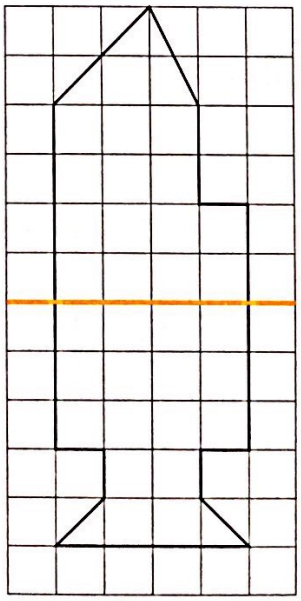

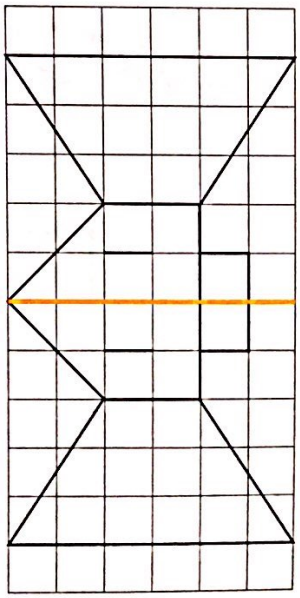

Colorie les figures si le trait orange est un axe de symétrie.

Scanné avec CamScanner

Date :

1

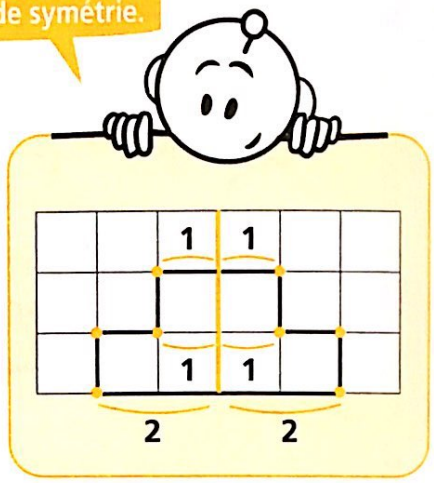

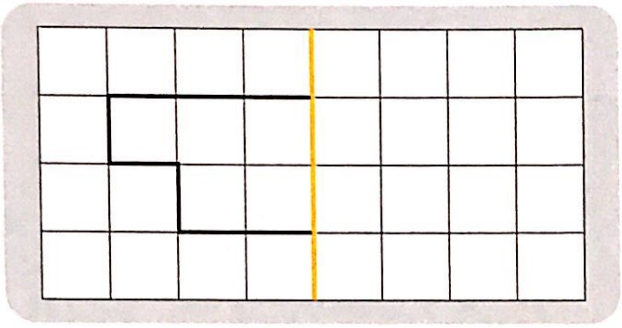

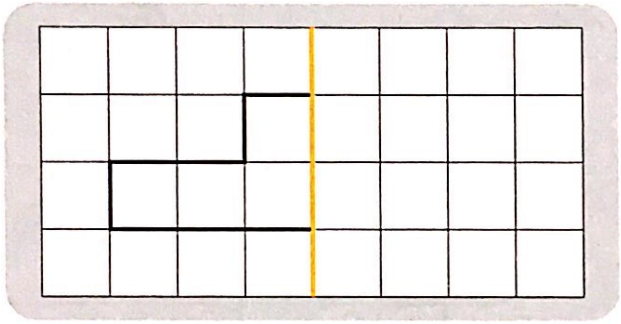

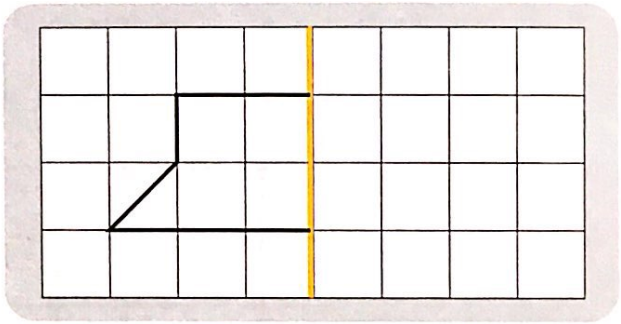

Complète ces figures par symétrie.

Compte bien le nombre de carreaux à partir de l'axe de symétrie.

2 Complète ces figures par symétrie.

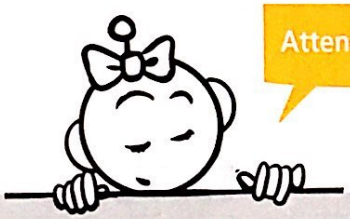

Attention, l'axe est horizontal !

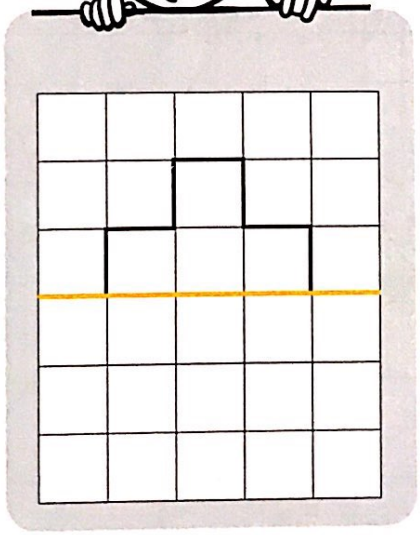

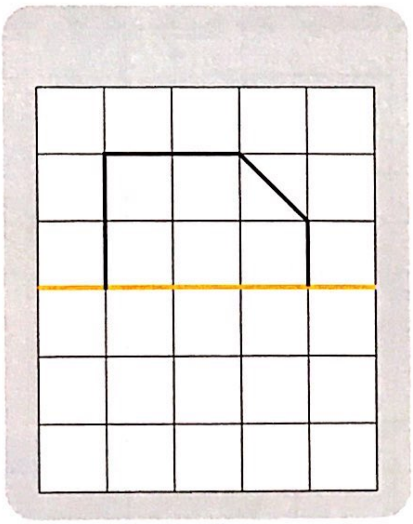

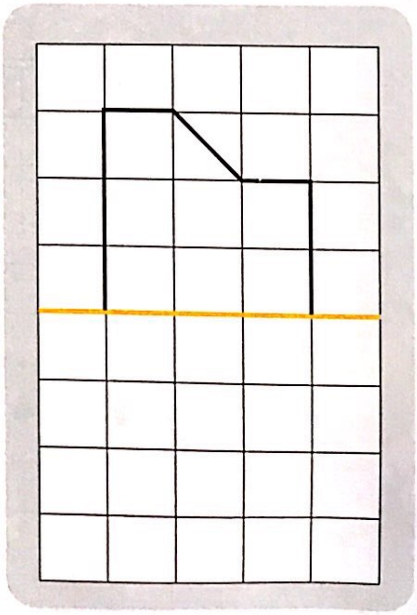

Scanné avec CamScanner