DEFI N°1 – classe CE1

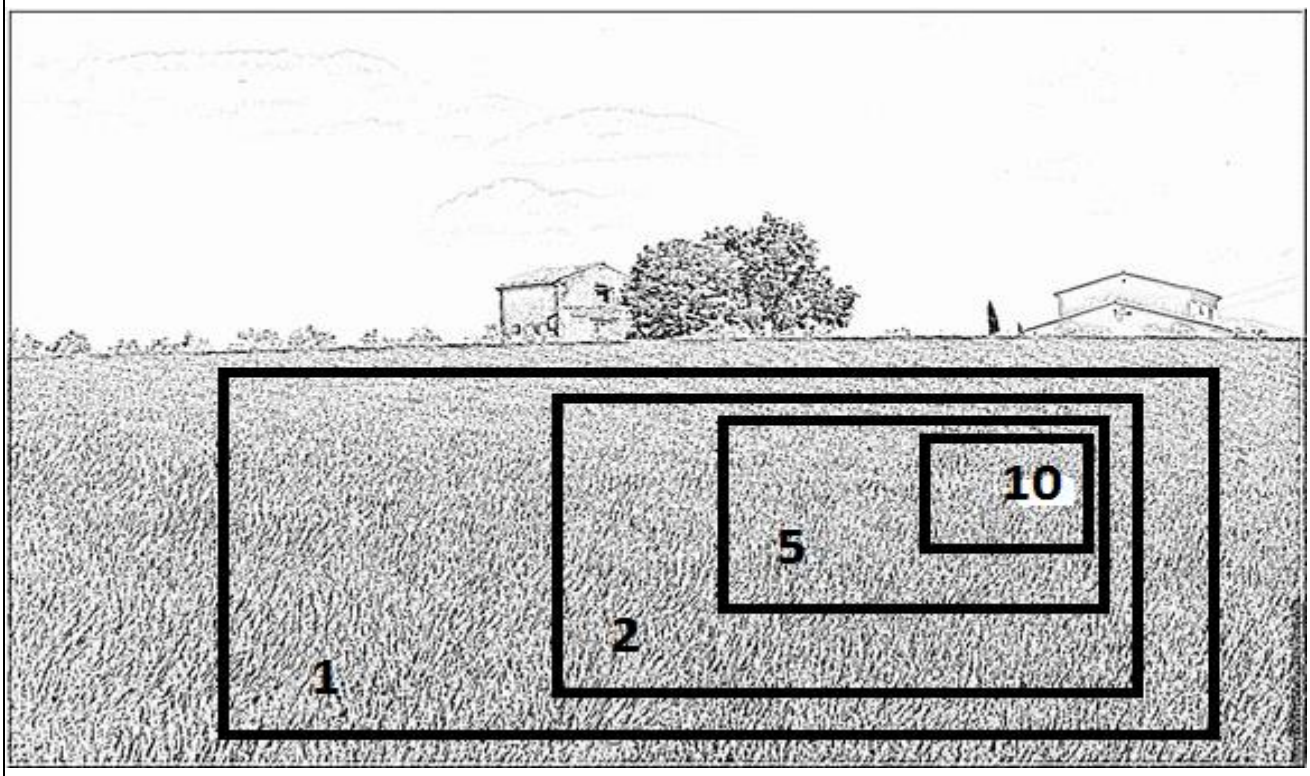

1. Parachute cible	sur 10 points

Une équipe de 4 parachutistes doit atterrir dans une des zones du champ.

Pour calculer le score de l'équipe, on ajoute les points gagnés par chaque parachutiste.

L'équipe a gagné 17 points. Trouve les 3 possibilités d'atterrissage ?

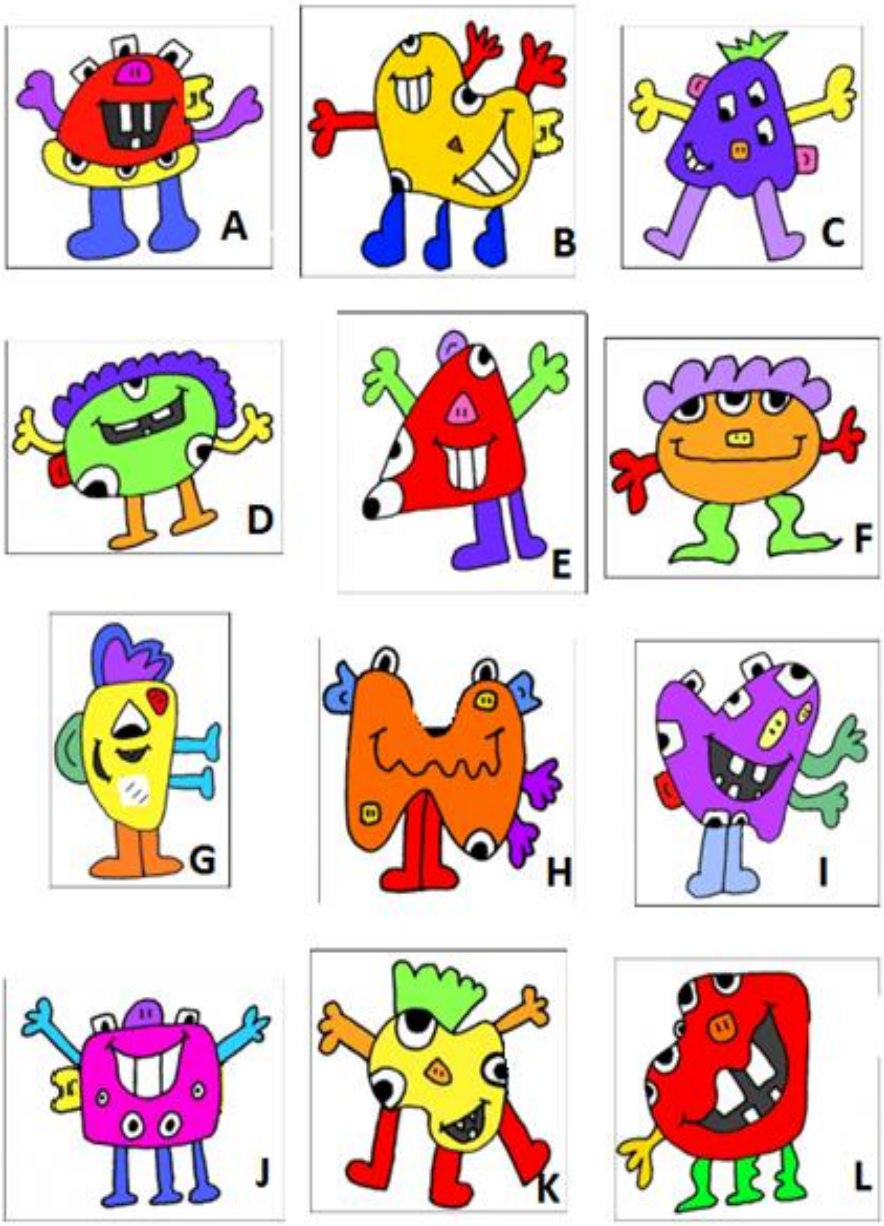

2. Quel monstre suis-je ?	sur 10 points

Je ne suis pas dans la colonne de droite.

Je ne suis pas sur la deuxième ligne.

Je suis à droite d'un camarade monstrueux.

J'ai 1 oreille et 3 pieds.

A
B
C
D
E
F
G
H
I
J
K
L

AIDES POSSIBLES

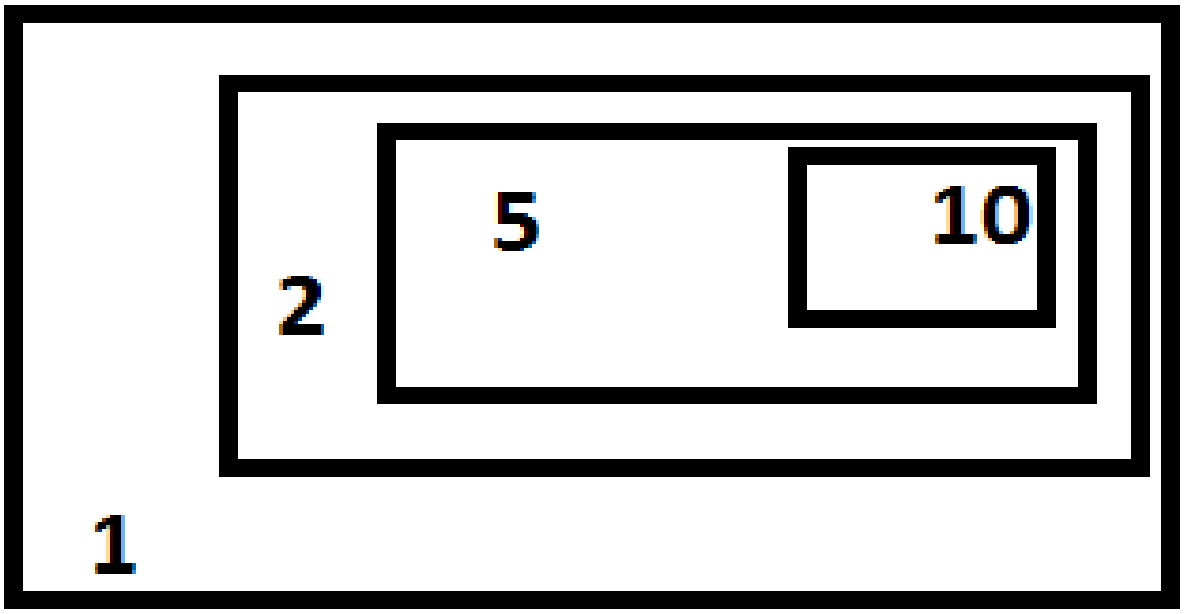

….+ …. + …. + …. = 17

….+ …. + …. + …. = 17

….+ …. + …. + …. = 17

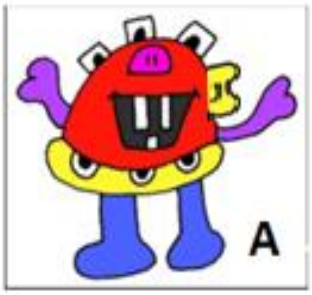
A

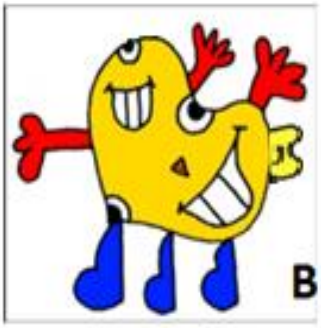
B

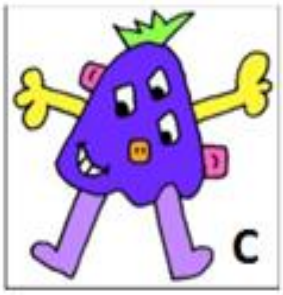
C

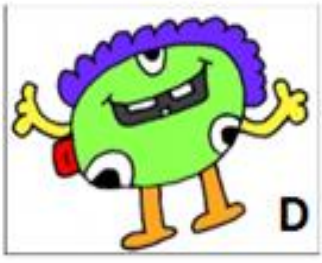
D

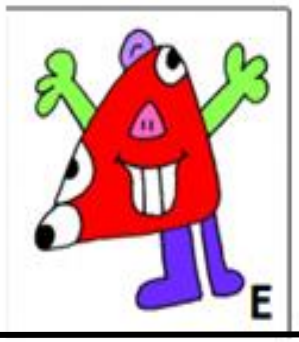
E

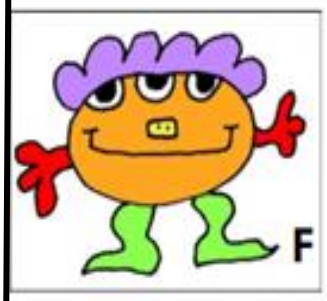
F

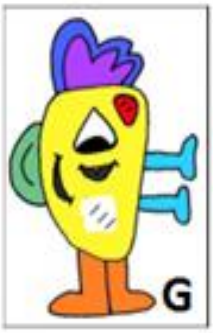
G

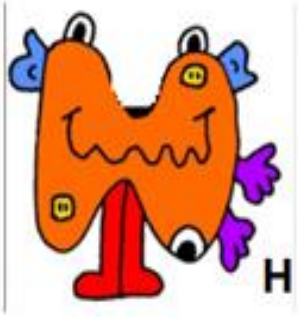
H

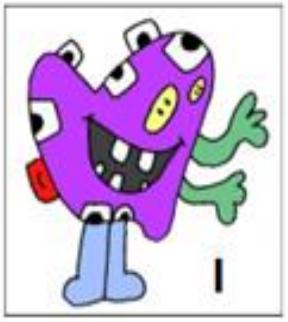
I

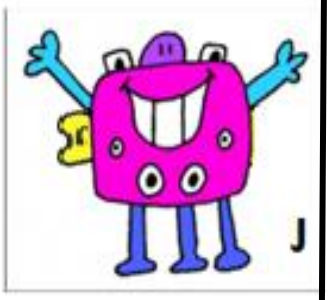
J

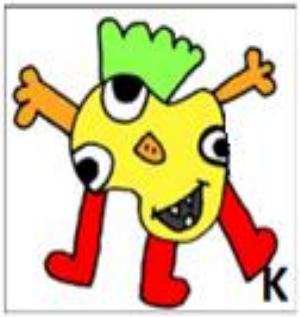
K

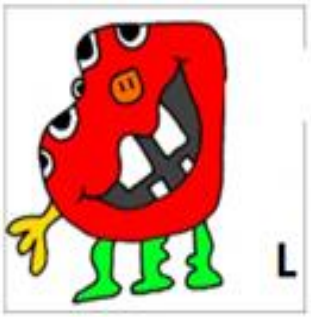
L

DEFI N° C - Fiche réponse

Ecole : Enseignant :	Classe :

1. Parachute cible (10 points)

….+ …. + …. + …. = 17

….+ …. + …. + …. = 17

….+ …. + …. + …. = 17

2. Quel monstre suis-je ? (10 points)

Je suis le monstre….. !

Score : …… **points**