REPRODUIRE DES POLYGONES

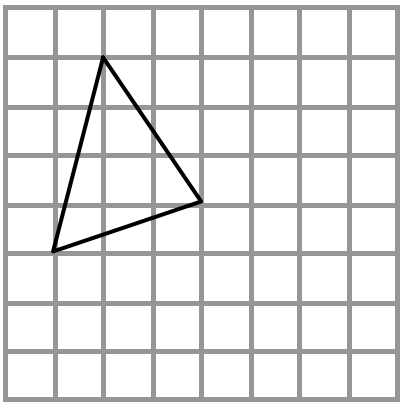

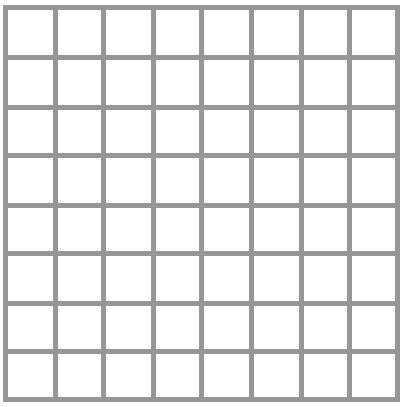

Reproduis chaque polygone et complète son étiquette.

Ce polygone s'appelle un

……..

Il possède …… côtés

et …… sommets.

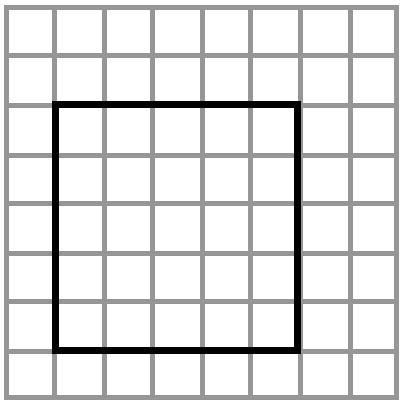

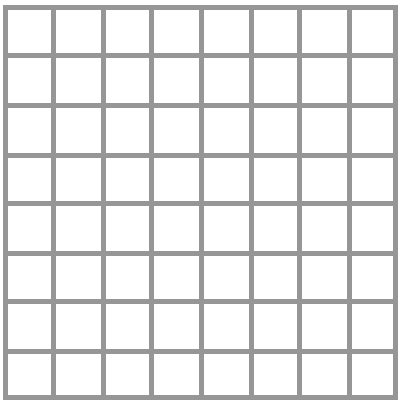

Ce polygone s'appelle un

……..

Il possède …… côtés

et …… sommets.

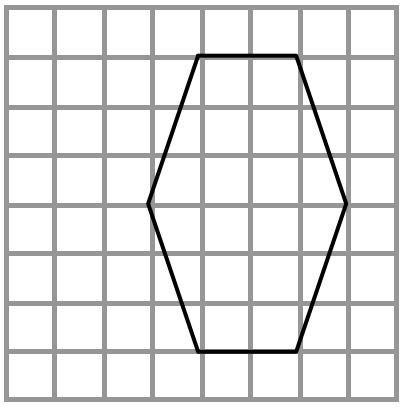

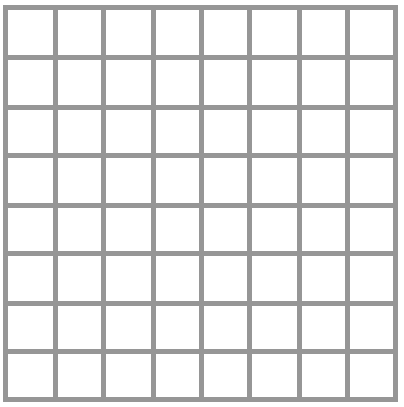

Ce polygone s'appelle un

……..

Il possède …… côtés

et …… sommets.

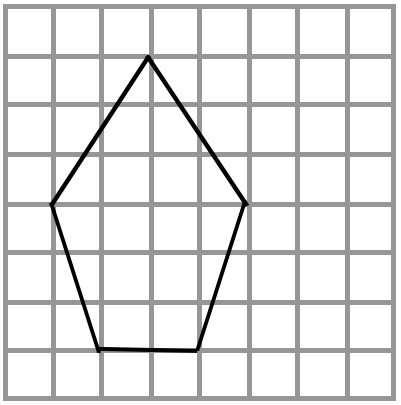

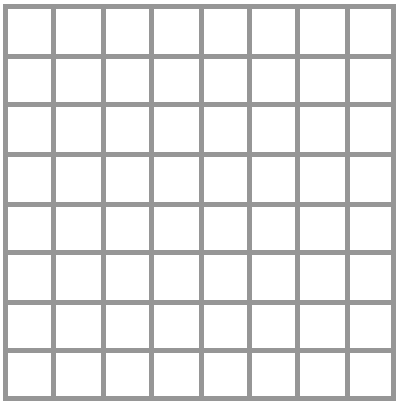

Ce polygone s'appelle un

……..

Il possède …… côtés

et …… sommets.

REPRODUIRE DES POLYGONES
SOLUTION

Reproduis chaque polygone et complète son étiquette.

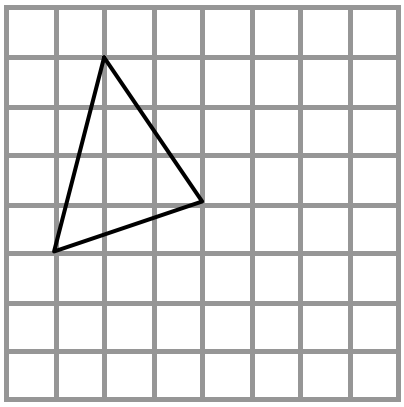

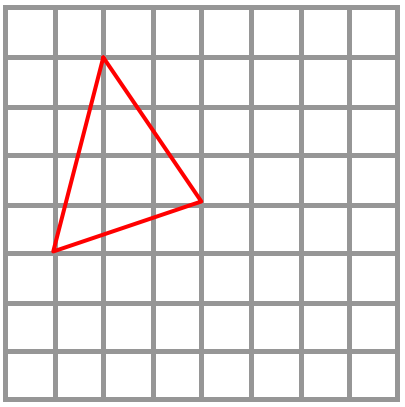

Ce polygone s'appelle un **triangle**.
Il possède **3** côtés et **3** sommets.

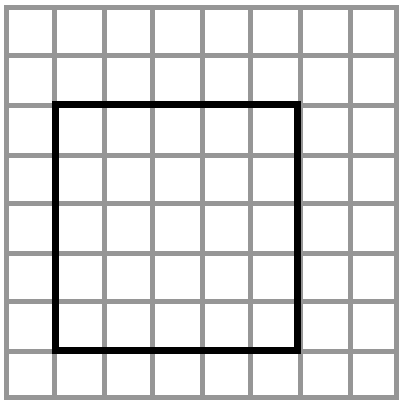

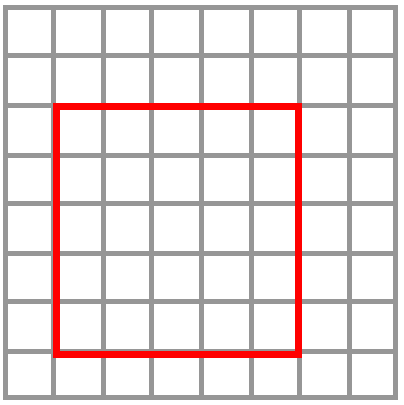

Ce polygone s'appelle un **carré**.
Il possède **4** côtés et **4** sommets.

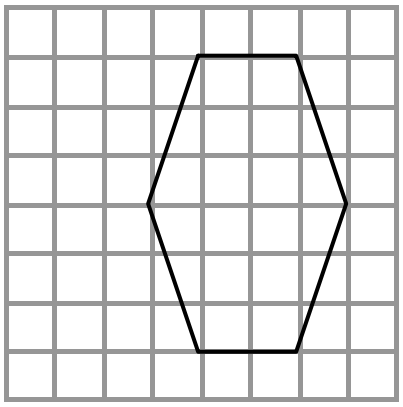

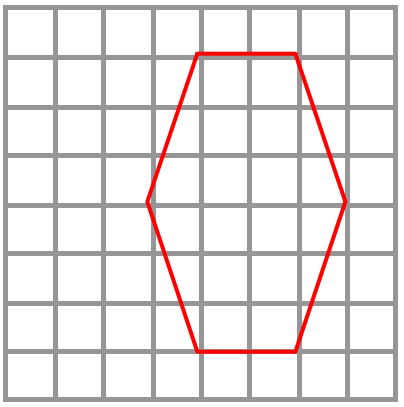

Ce polygone s'appelle un **hexagone**.
Il possède **6** côtés et **6** sommets.

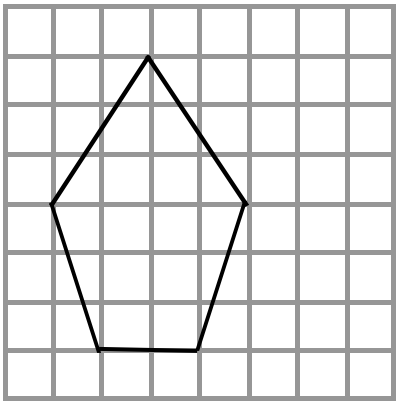

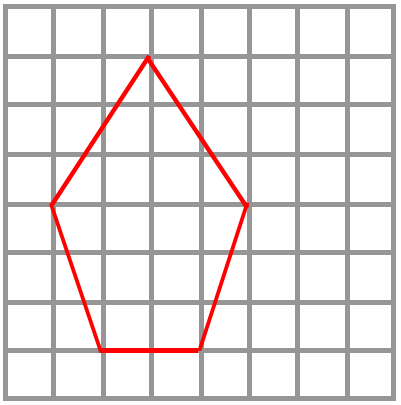

Ce polygone s'appelle un **pentagone**.
Il possède **5** côtés et **5** sommets.