51 Les nombres de 0 à 79

Date :

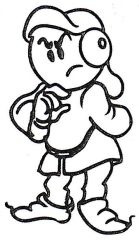

1

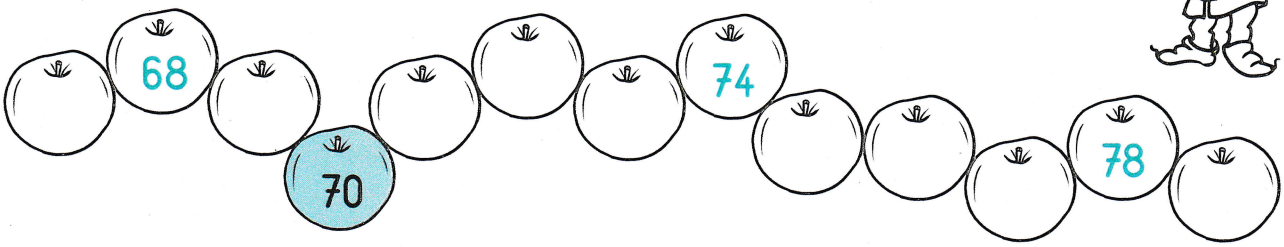

Complète la frise.

2

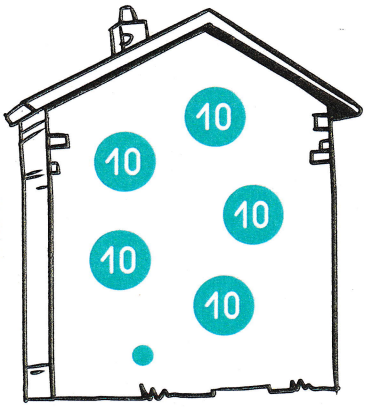

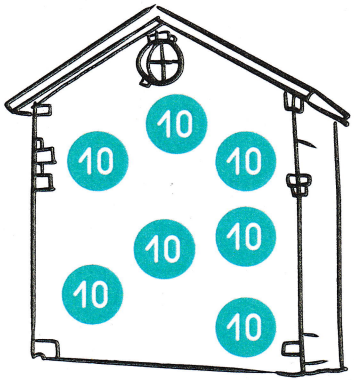

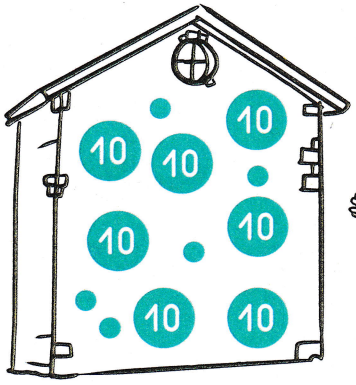

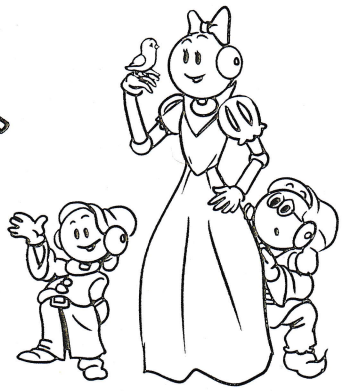

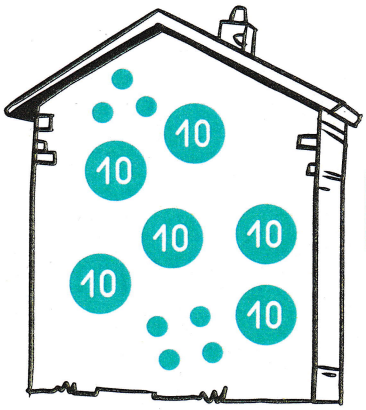

Écris le nombre qui correspond à chaque maison.

10 = 1 dizaine ● = 1 unité

3 Écris le nombre de dizaines et d'unités pour chaque lit.

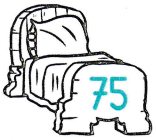

____ dizaines ____ unités

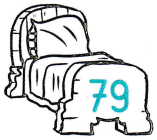

____ unités ____ dizaines

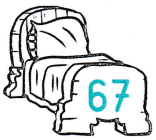

____ unités ____ dizaines

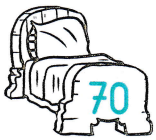

____ dizaines ____ unité