Les soustractions de dizaines entières

Date :

1

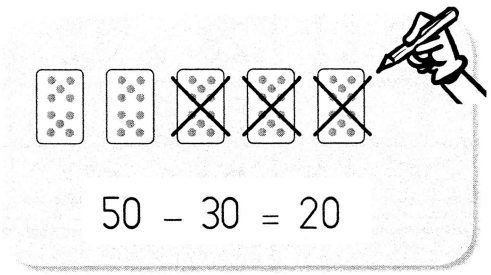

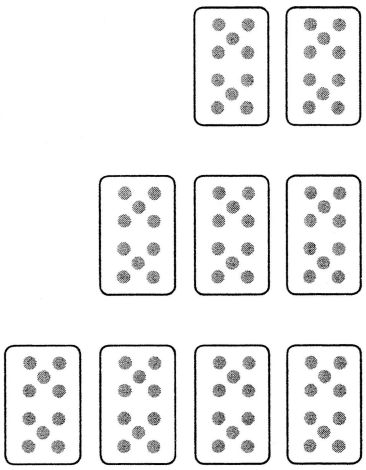

Calcule.

20 – 10 = ____

30 – 10 = ____

40 – 20 = ____

2

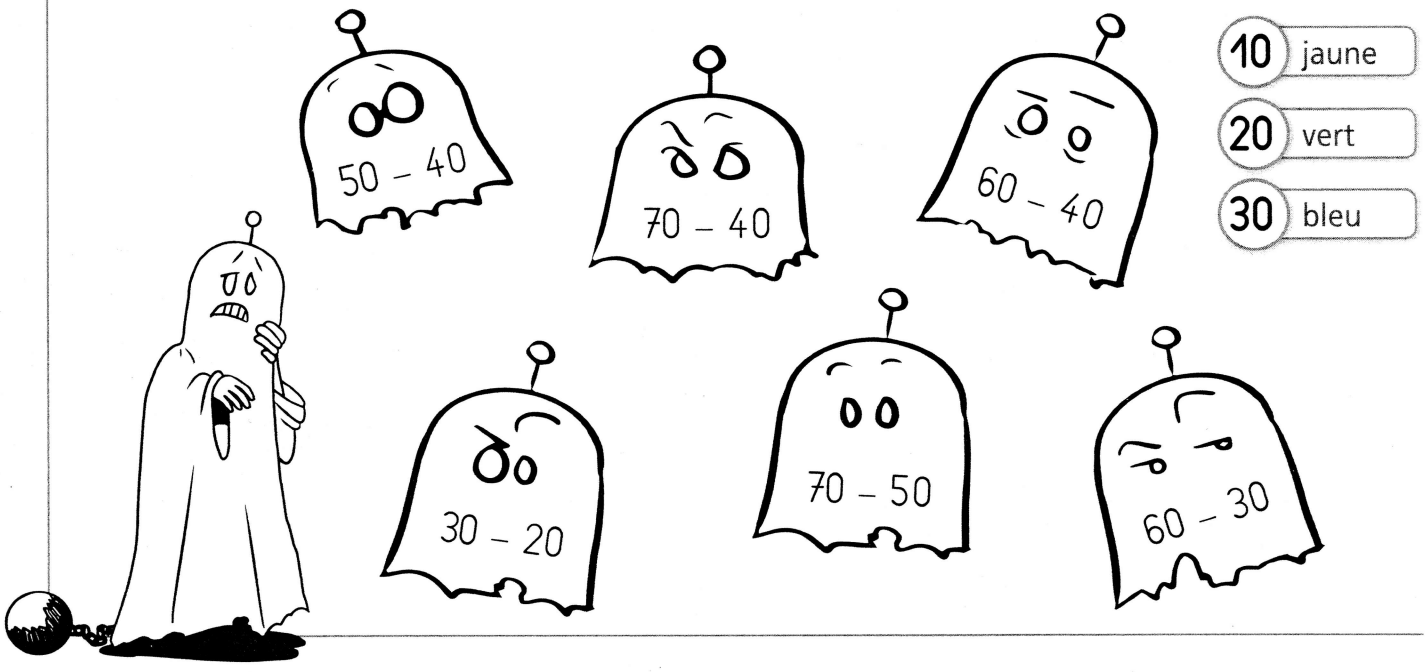

Colorie les fantômes selon le code couleur.

3 Calcule.

40 – 10 = ____	40 – 30 = ____	70 – 10 = ____
30 – 20 = ____	60 – 40 = ____	60 – 30 = ____