4 pièces de 2 €

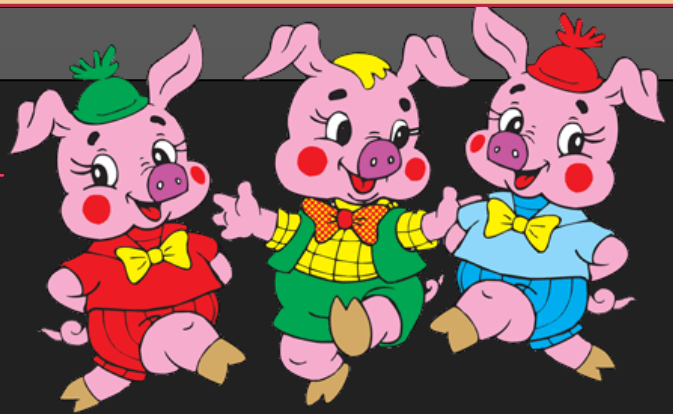

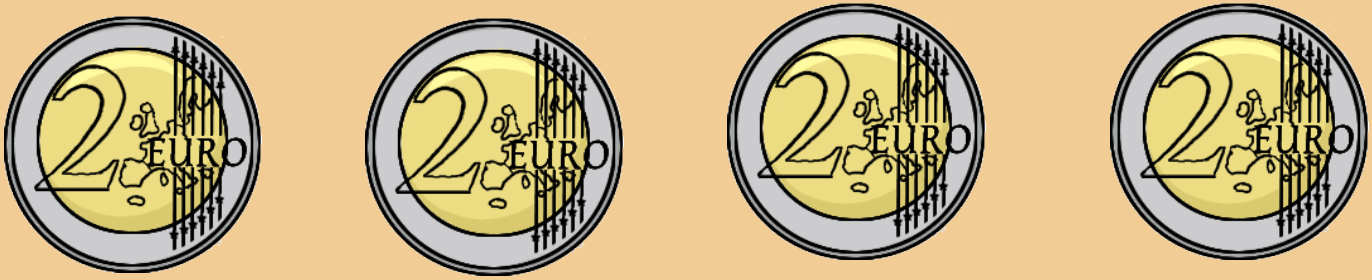

Calcule la somme de la tirelire !

8 €

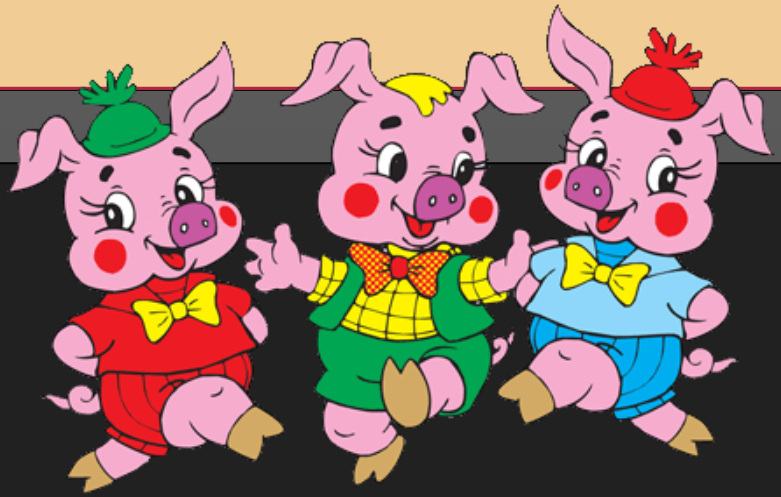

3 billets de 5 €

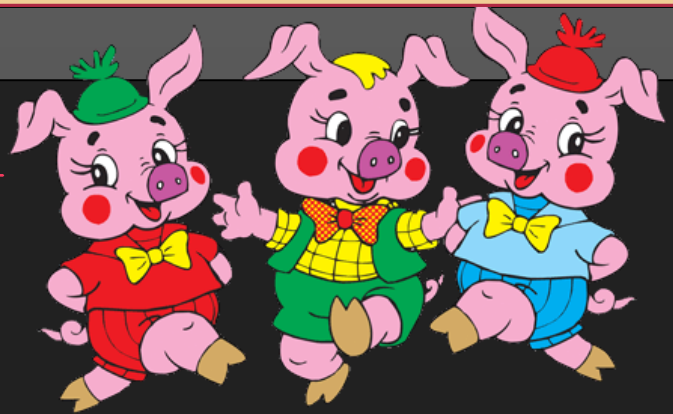

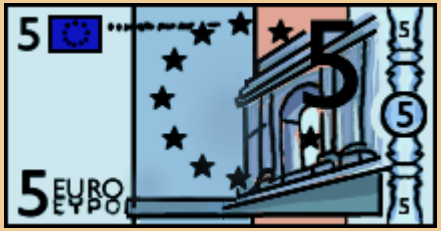

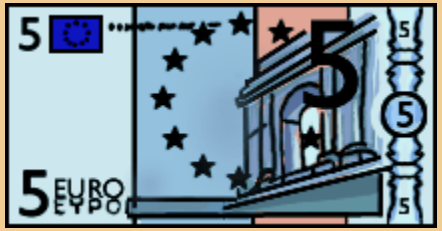

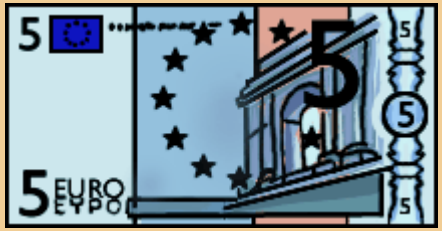

Calcule la somme de la tirelire !

15 €

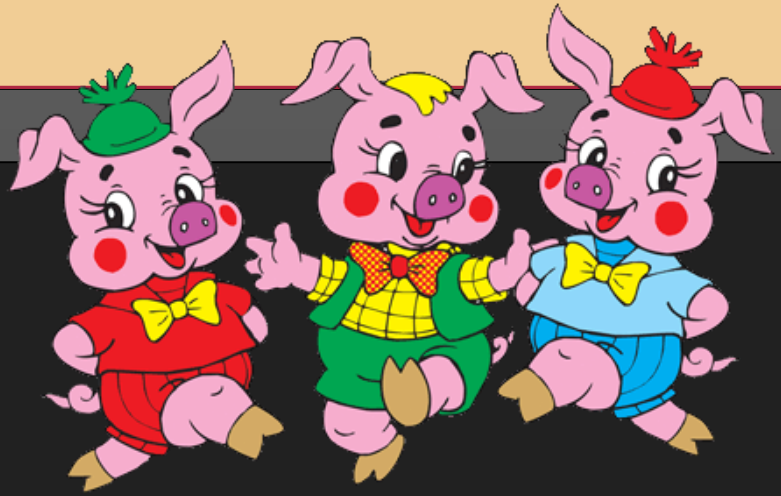

5 pièces de 2 €

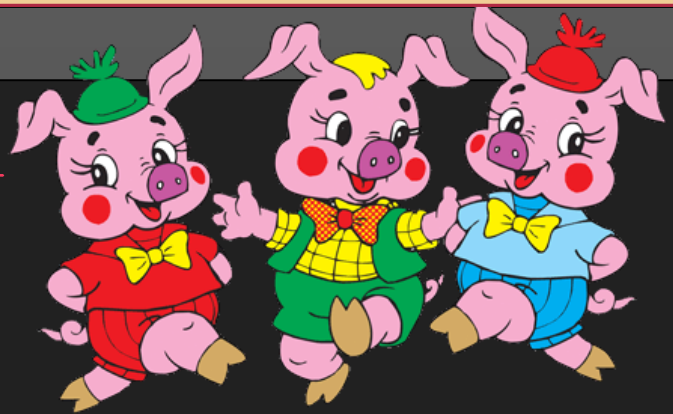

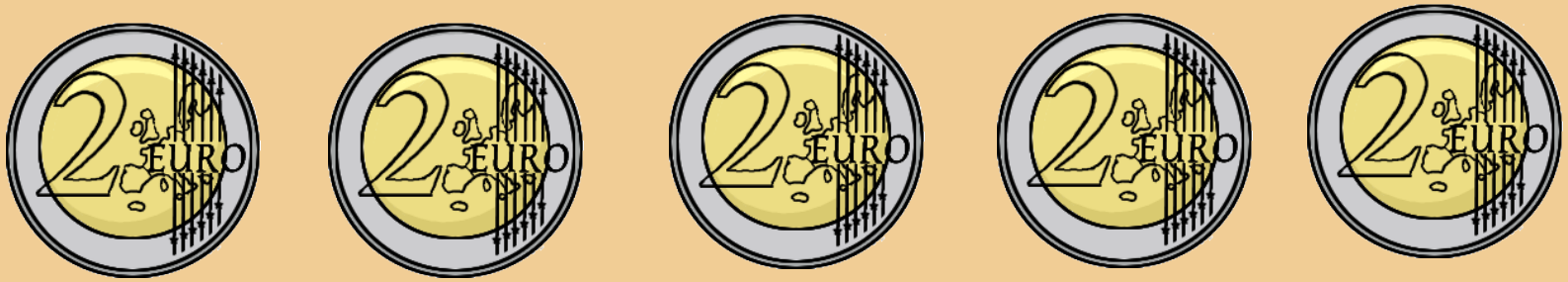

Calcule la somme de la tirelire !

10 €

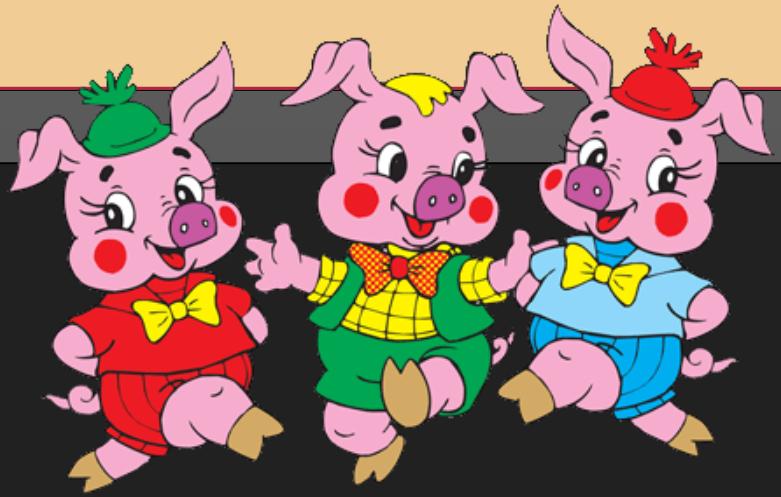

6 pièces de 1 €

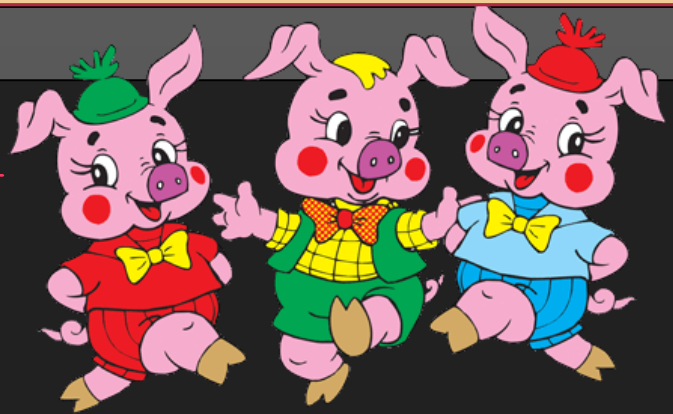

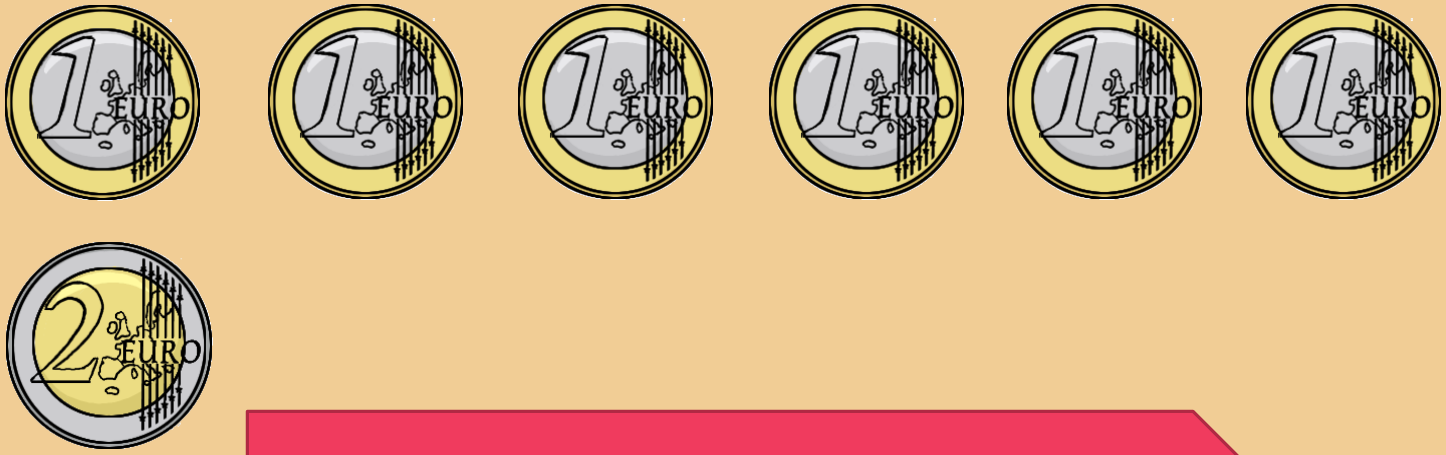

et 1 pièce de 2 €

Calcule la somme de la tirelire !

8 €

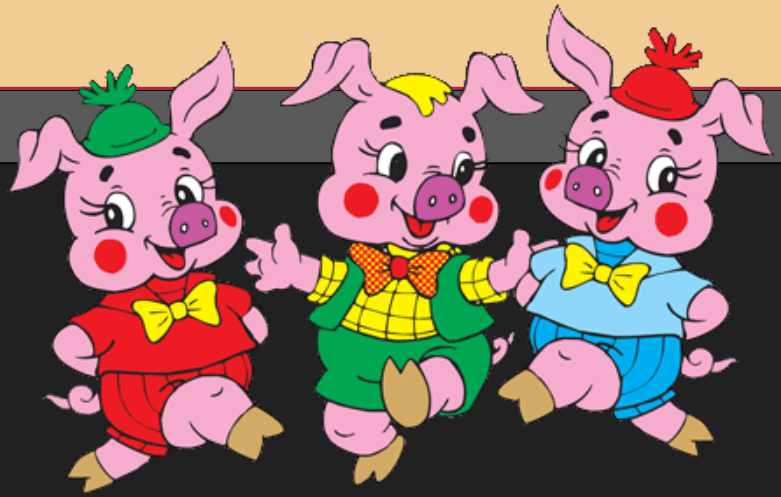

1 billet de 5 € et 2 pièces de 2 €

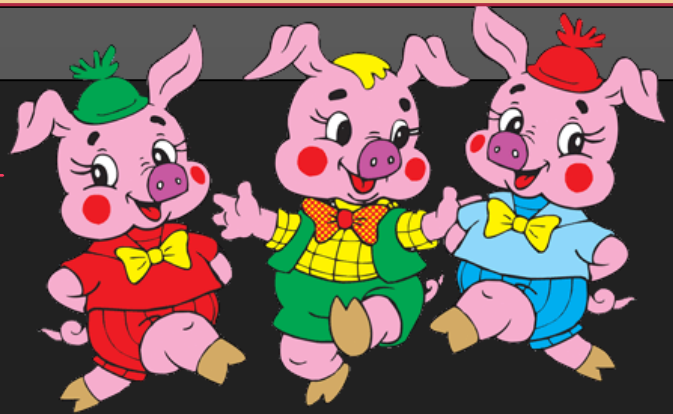

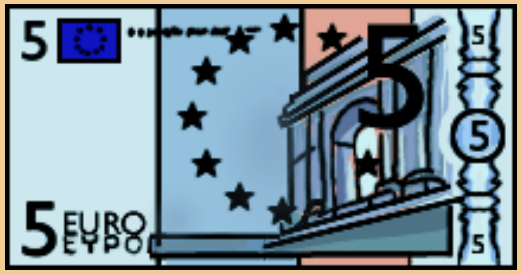

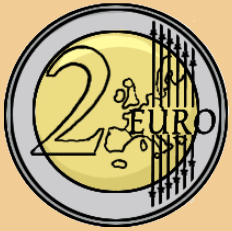

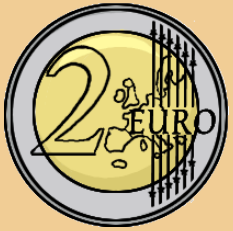

Calcule la somme de la tirelire !

9 €

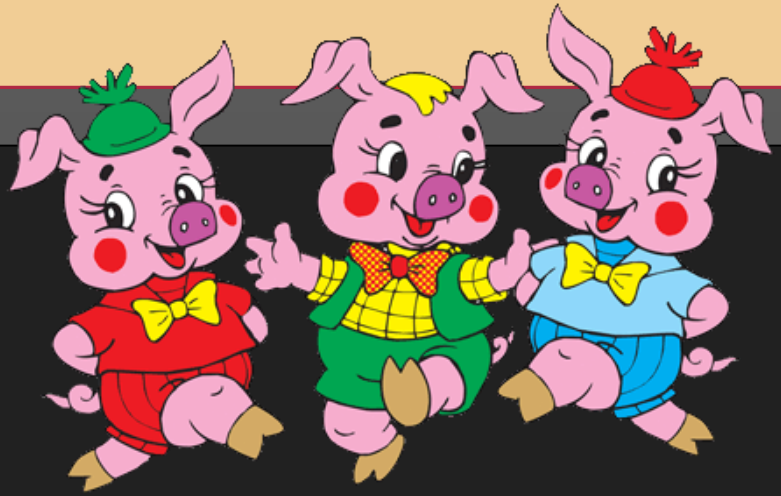

6 fois 2€

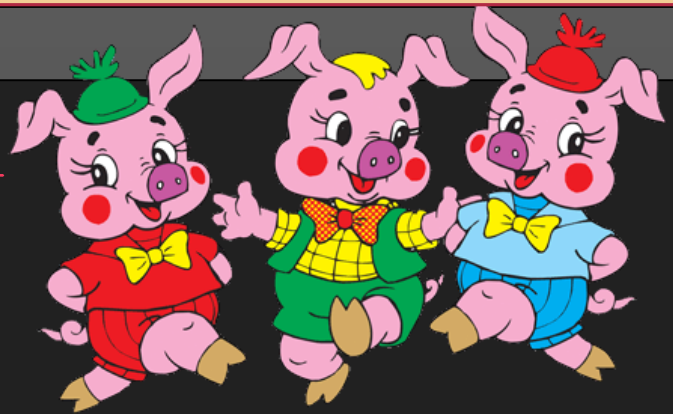

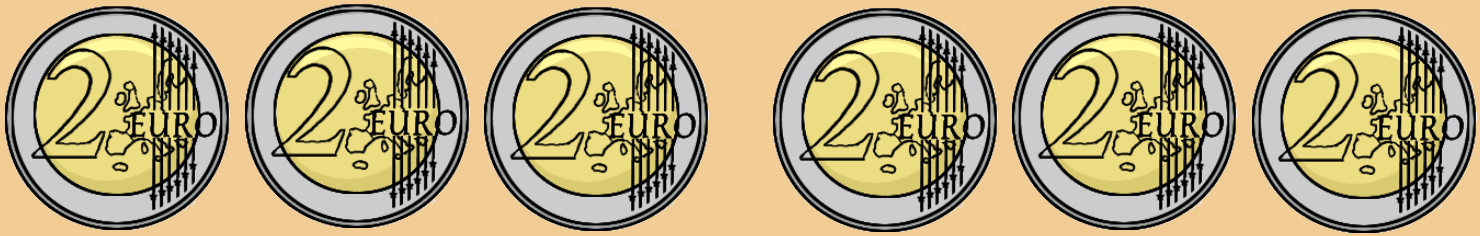

Calcule la somme de la tirelire !

12 €

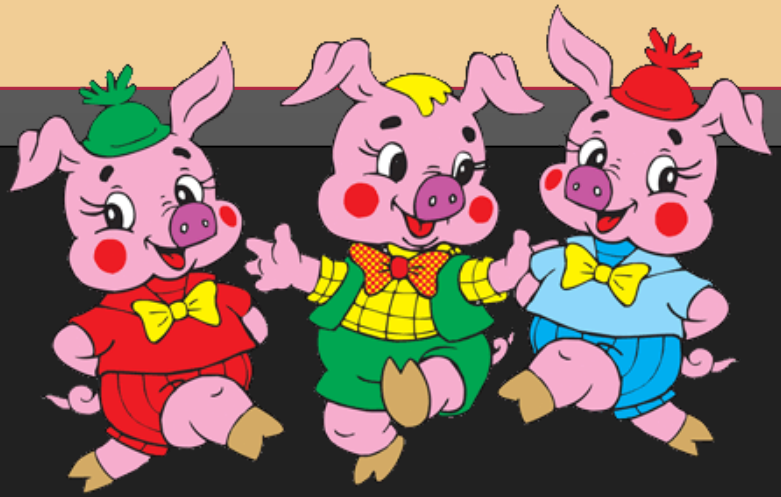

5 fois 10 €

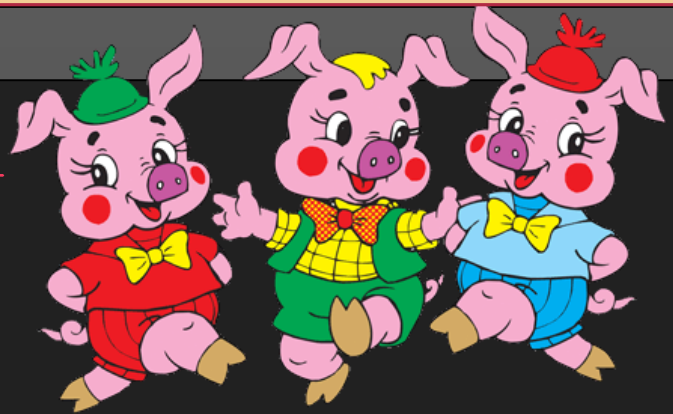

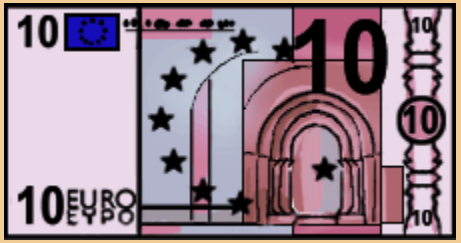

Calcule la somme de la tirelire !

10
10
10
10 EURO

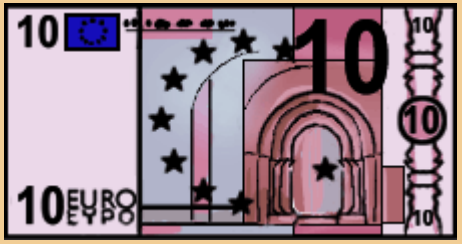
10
10
10
10 EURO

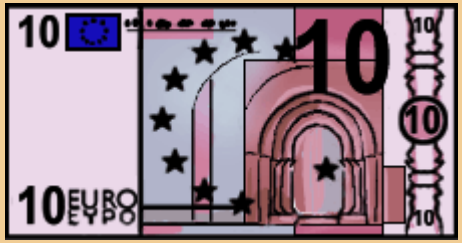
10
10
10
10 EURO

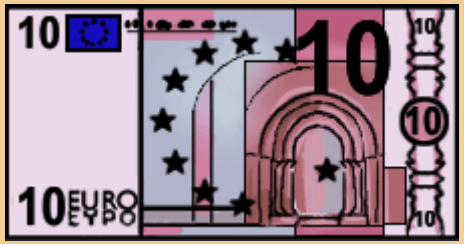
10
10
10
10 EURO

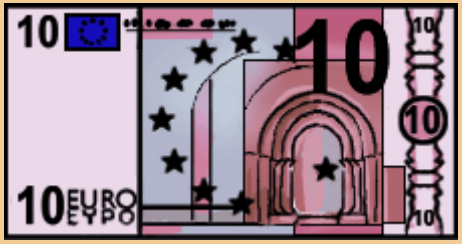
10
10
10
10 EURO

50 €

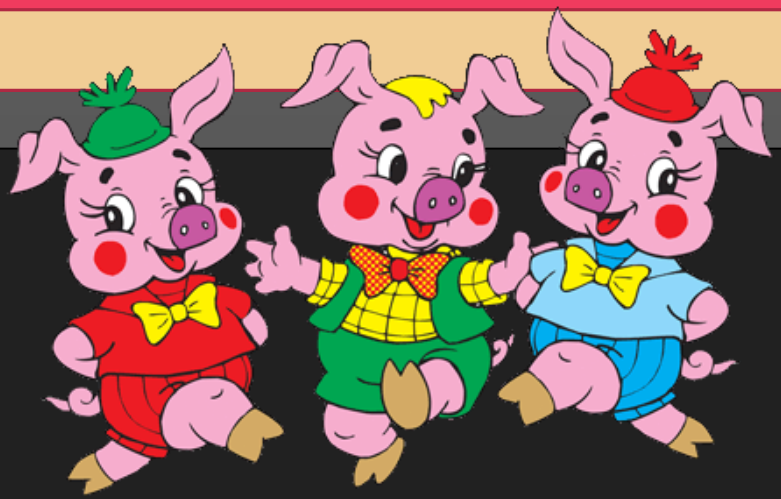

3 fois 20 €

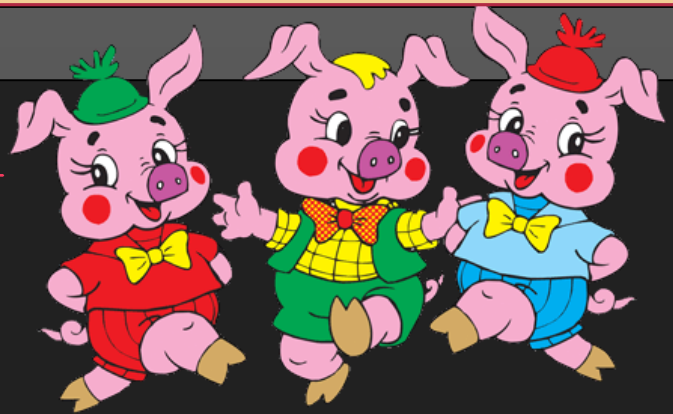

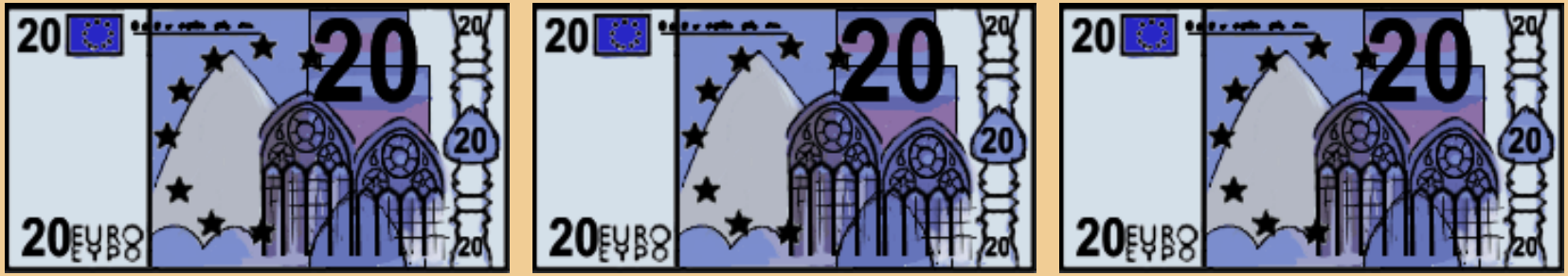

Calcule la somme de la tirelire !

60 €

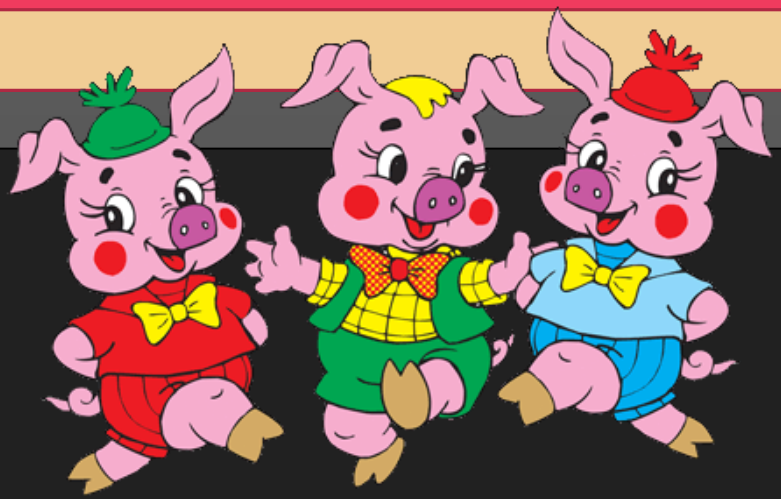

4 fois 10 € et 2 €

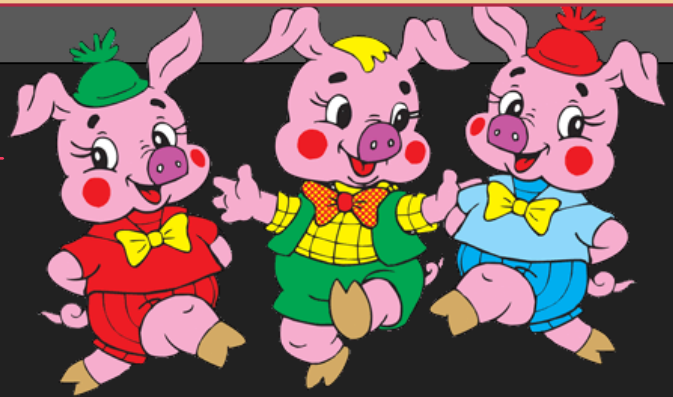

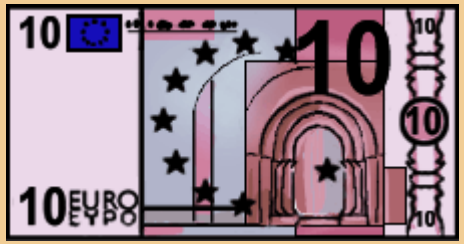

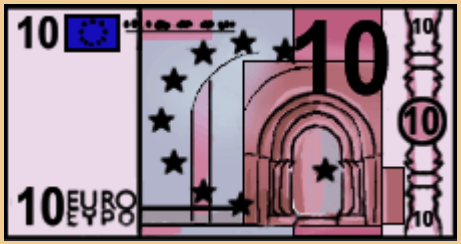

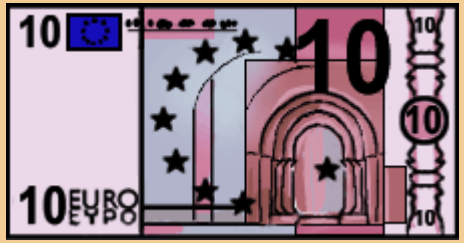

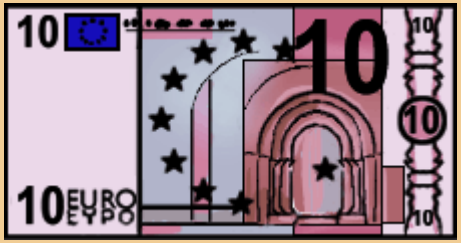

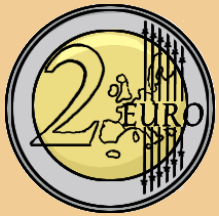

Calcule la somme de la tirelire !

42 €

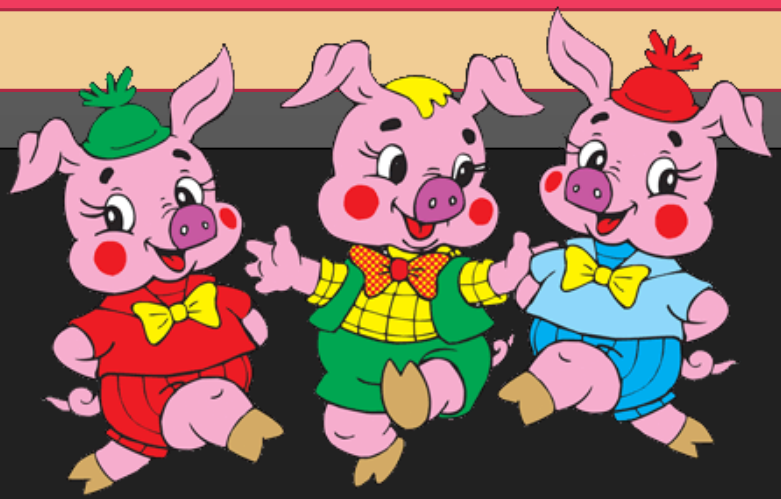

10 fois 1 € et 1 billet de 50 €

Calcule la somme de la tirelire !

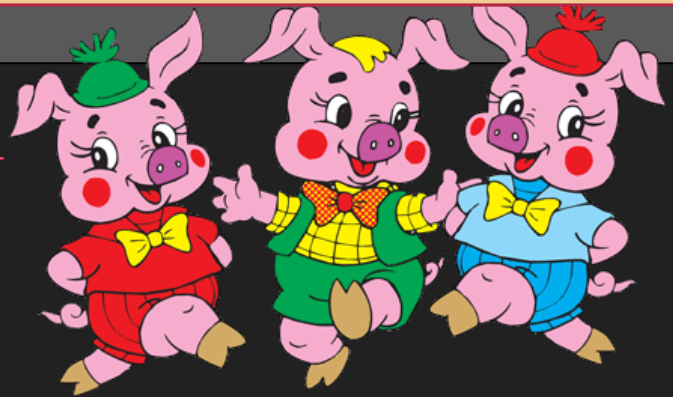

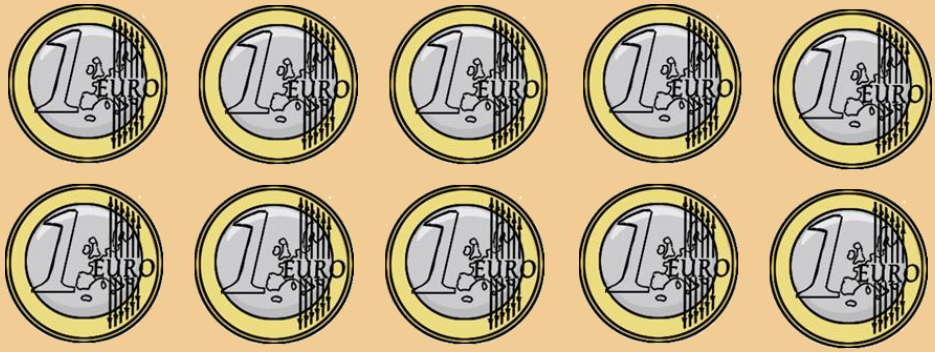

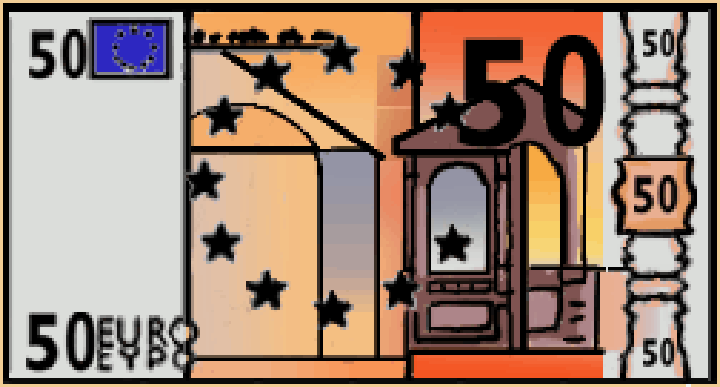

60 €

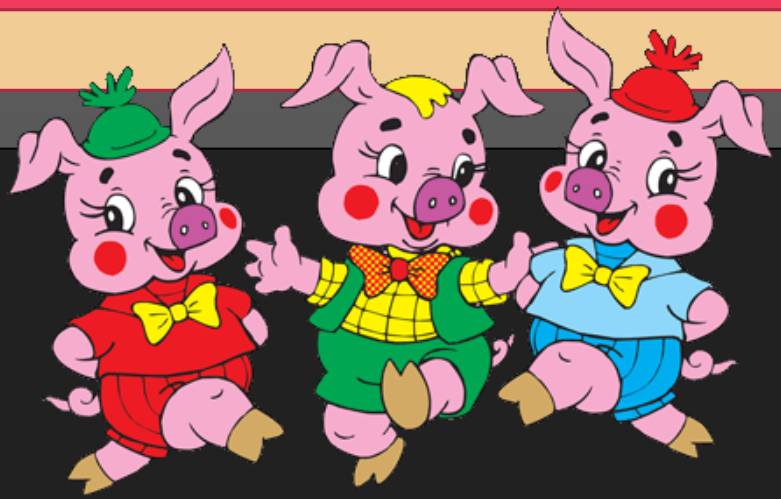

3 fois 20 € et 2 pièces de 2€

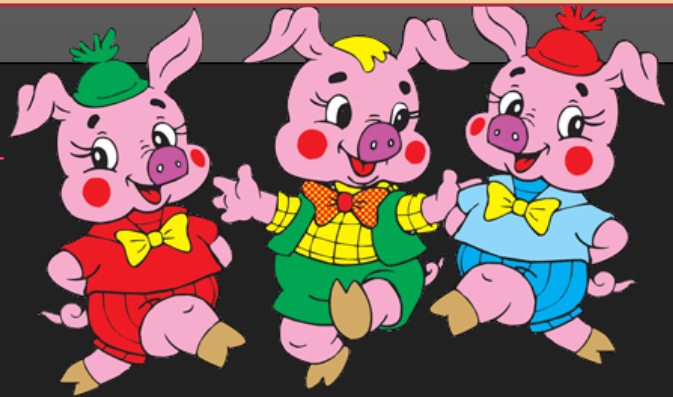

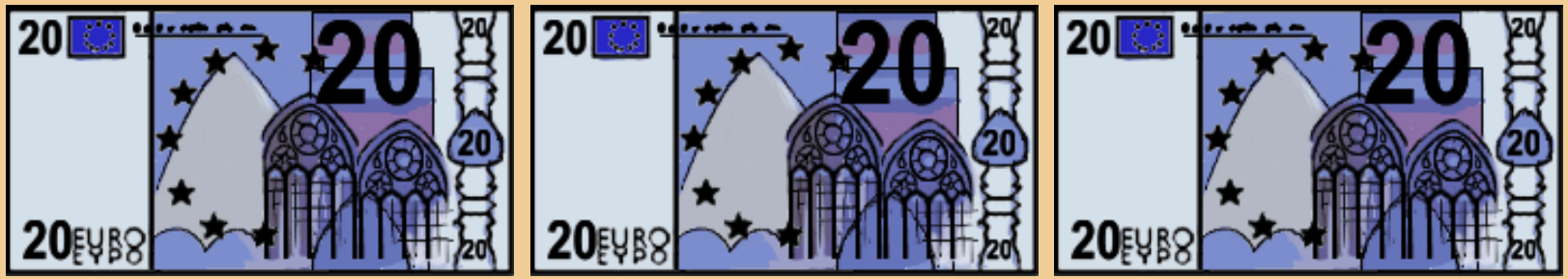

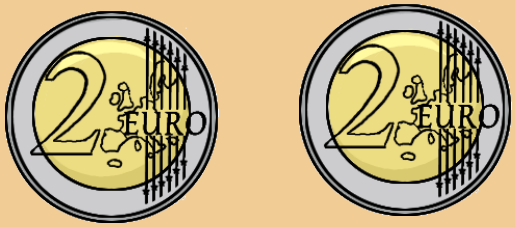

Calcule la somme de la tirelire !

64 €

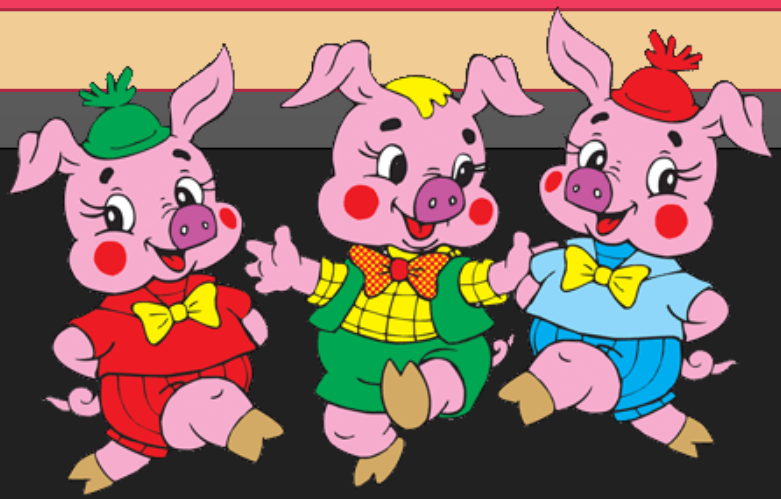

8 fois 5 €

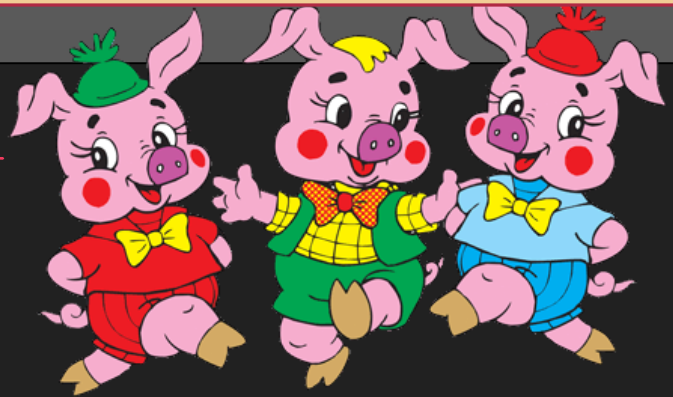

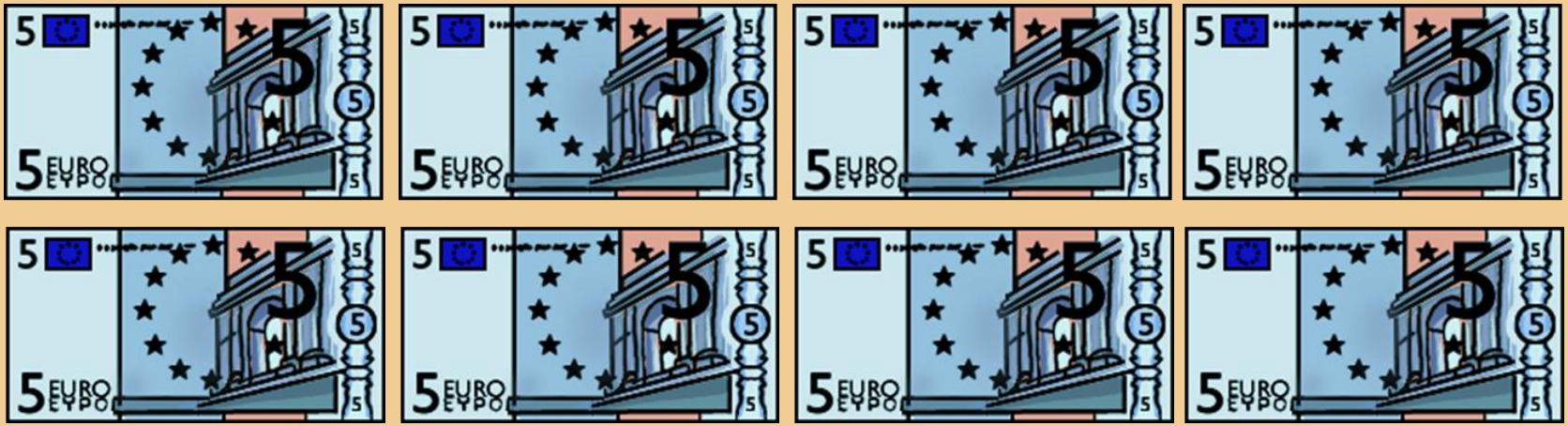

Calcule la somme de la tirelire !

40 €

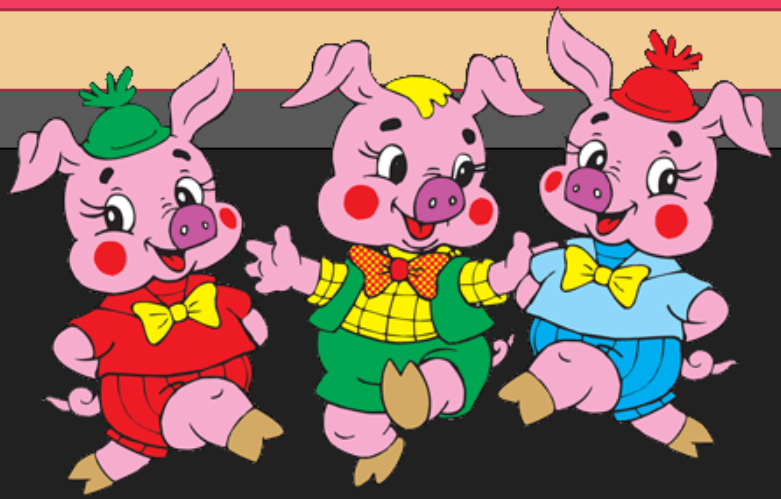

Tu as 12 points : BRAVO !
Tu as 10 points : c'est bien !
Tu as moins de 10 points : entraîne – toi avec les pièces et les billets.

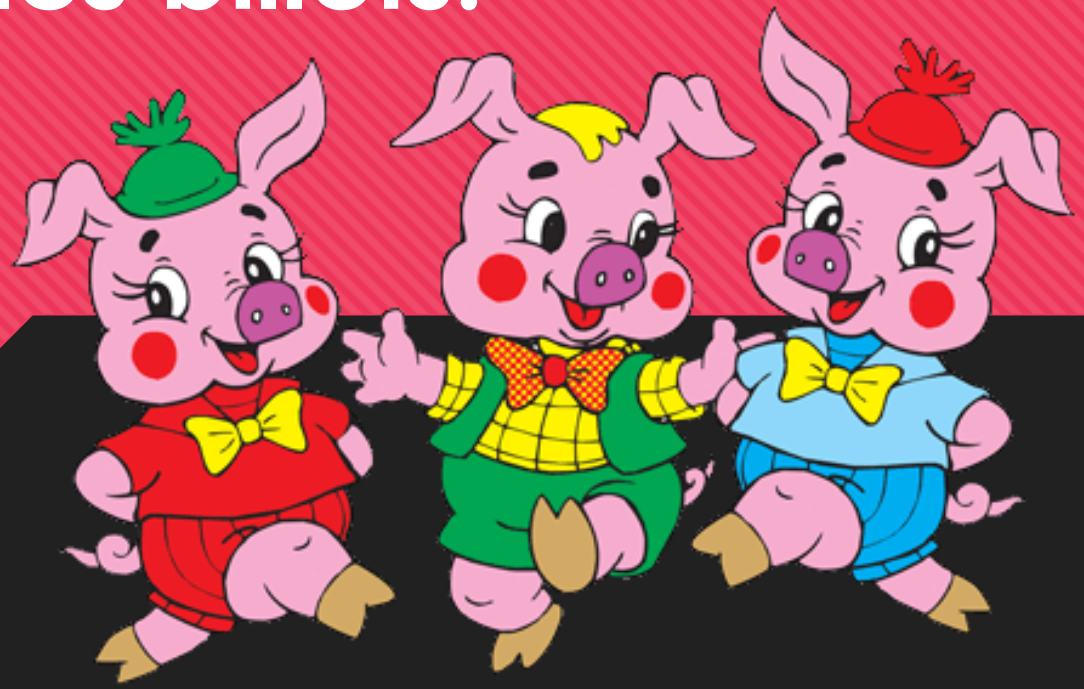