Rendre la monnaie ce2 (2)

Rendre la monnaie

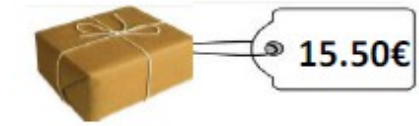

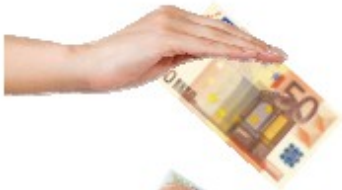

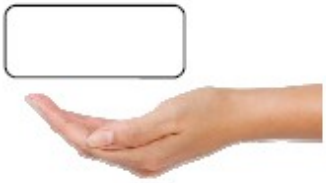

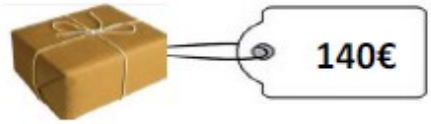

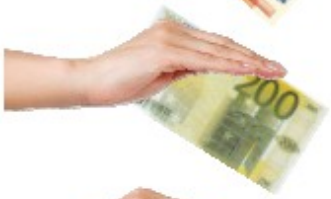

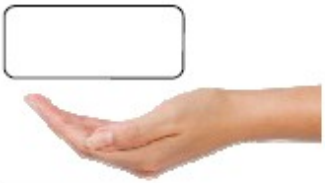

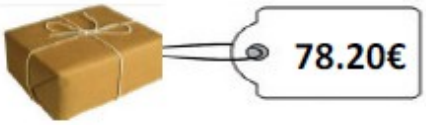

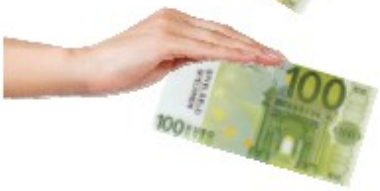

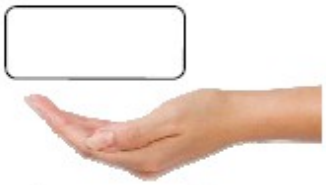

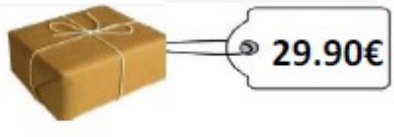

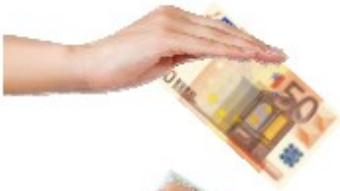

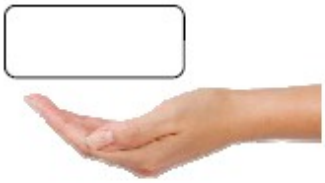

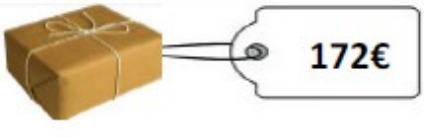

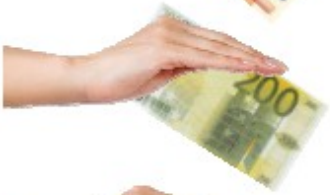

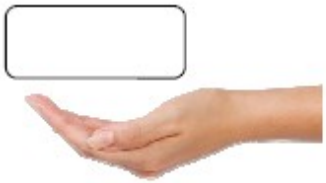

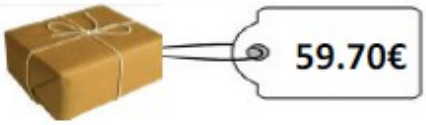

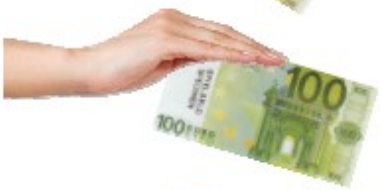

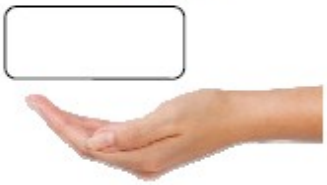

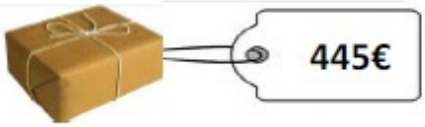

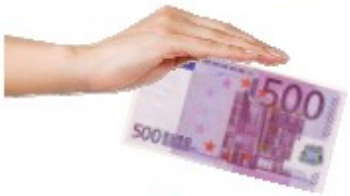

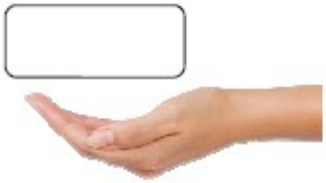

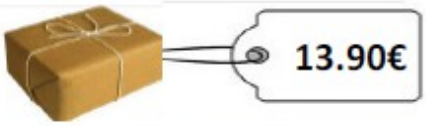

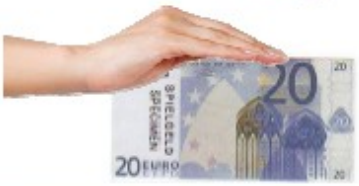

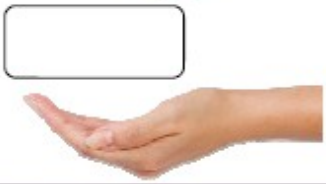

Calcule le rendu de monnaie

La correction

Rendre la monnaie

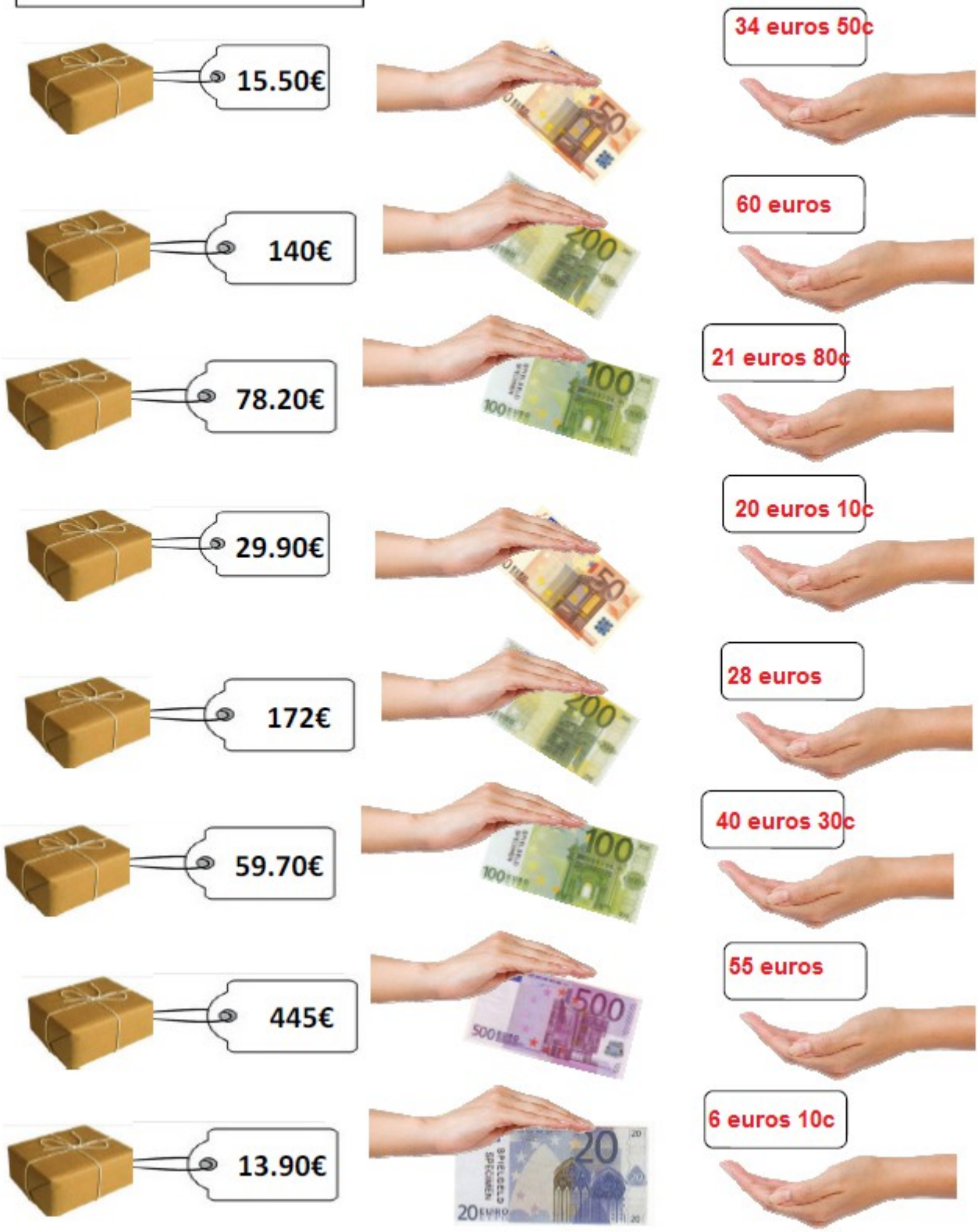

Calcule le rendu de monnaie