Je m'entraîne

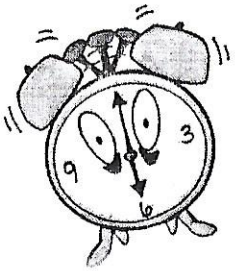

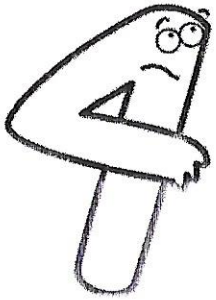

Date

Prénom

Exercice n° 1

/7

Ecris l'heure sous chaque horloge.

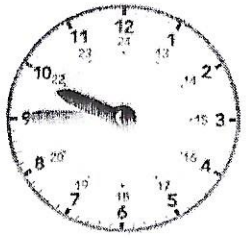

9 h 45

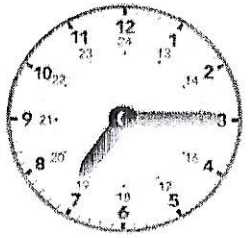

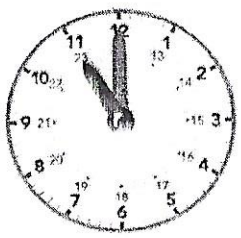

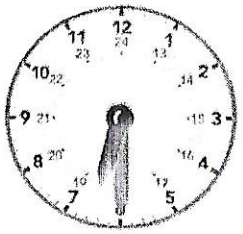

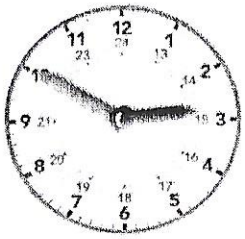

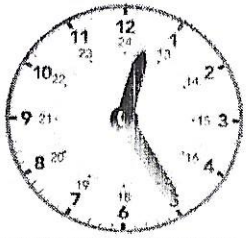

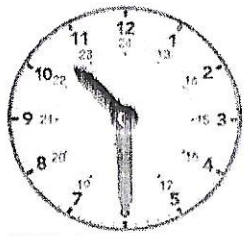

Exercice n° 2

/7

Dessine les aiguilles.

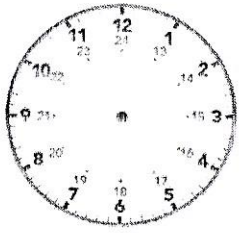

3 h 00 min

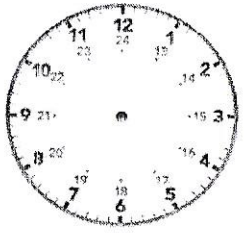

8 h 30 min

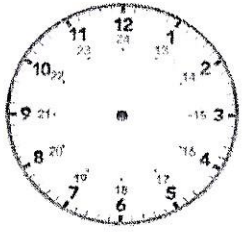

2 h 20 min

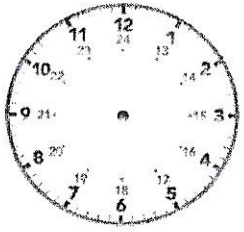

5 h 00 min

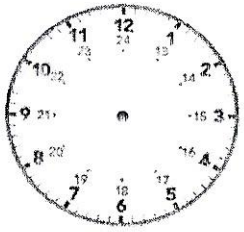

4 h 45 min

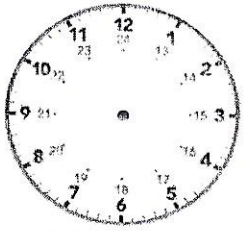

11 h 15 min

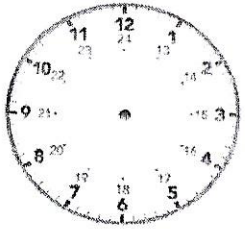

9 h 35 min