# Je m'entraîne

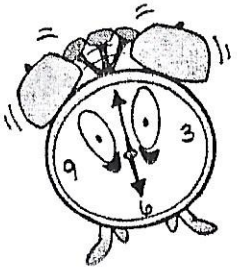

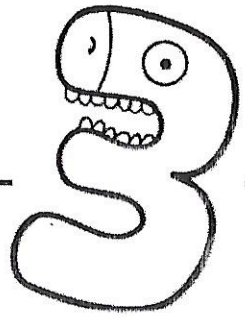

Date

Prénom

## Exercice n° 1

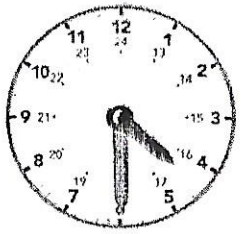

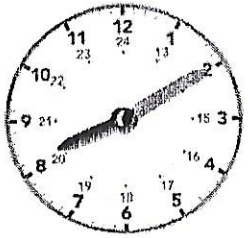

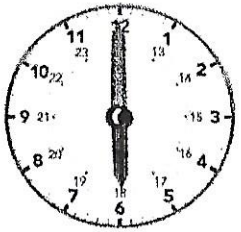

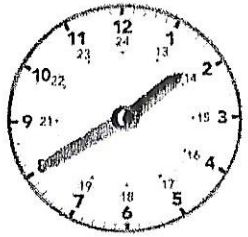

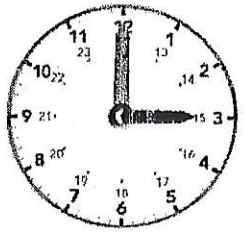

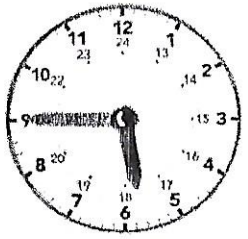

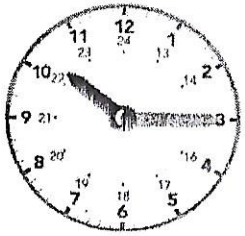

Ecris l'heure sous chaque horloge.

/7

## Exercice n° 2

Dessine les aiguilles.

/7

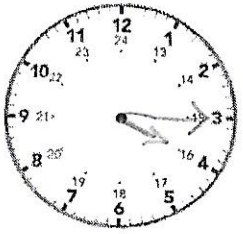

4 h 15 min

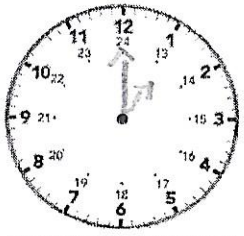

1 h 00 min

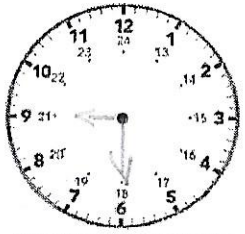

9 h 30 min

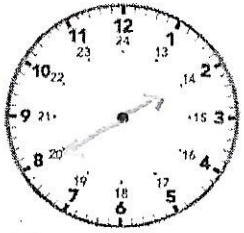

2 h 40 min

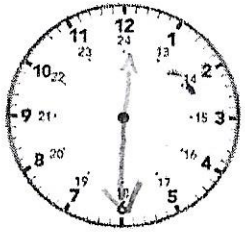

12 h 30 min

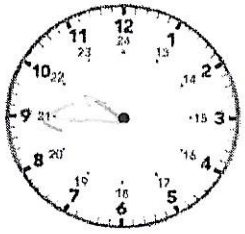

10 h 45 min

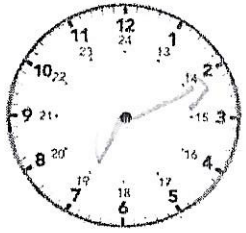

7 h 10 min