Reconnaître les solides

1/ Relie les objets au solide qui leur ressemble :

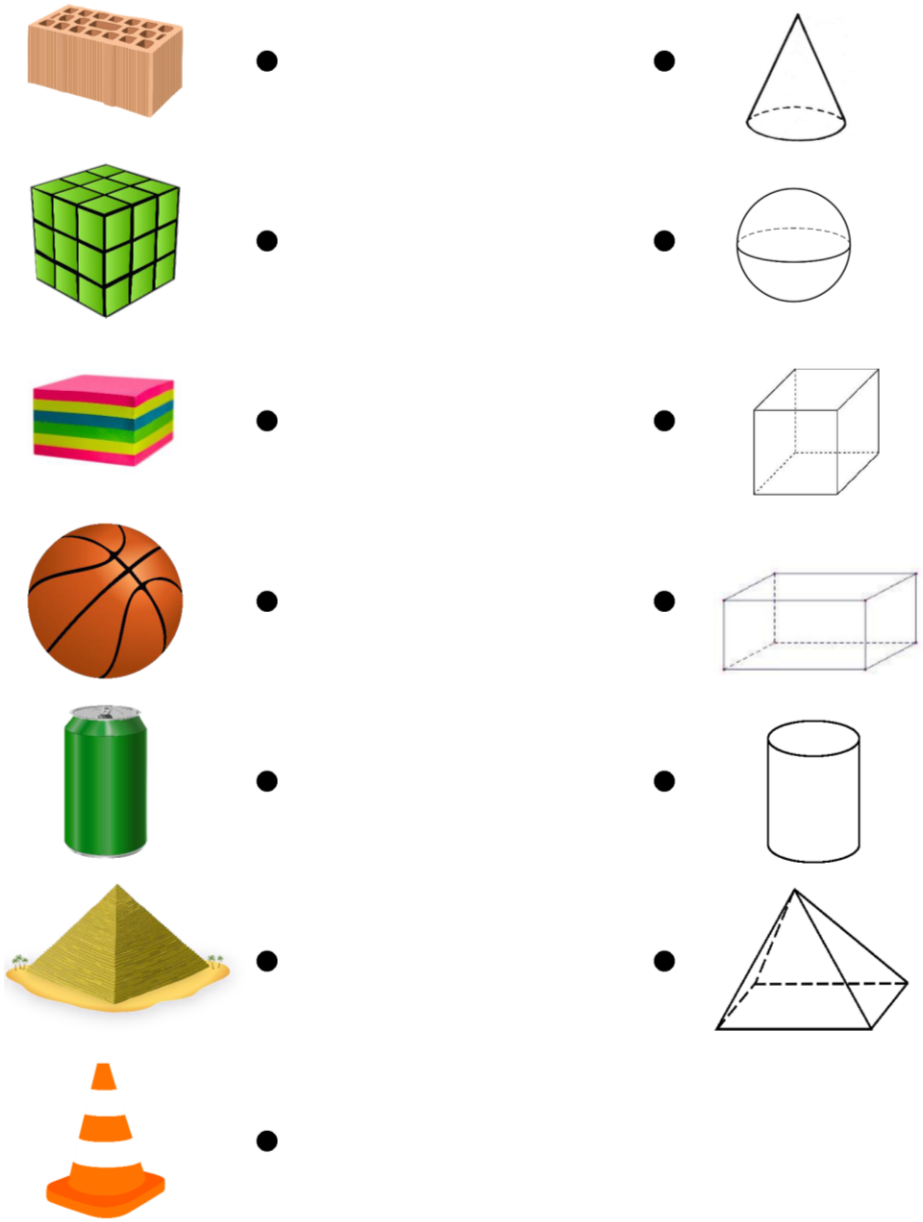

2 / Relie les objets à leur empreinte

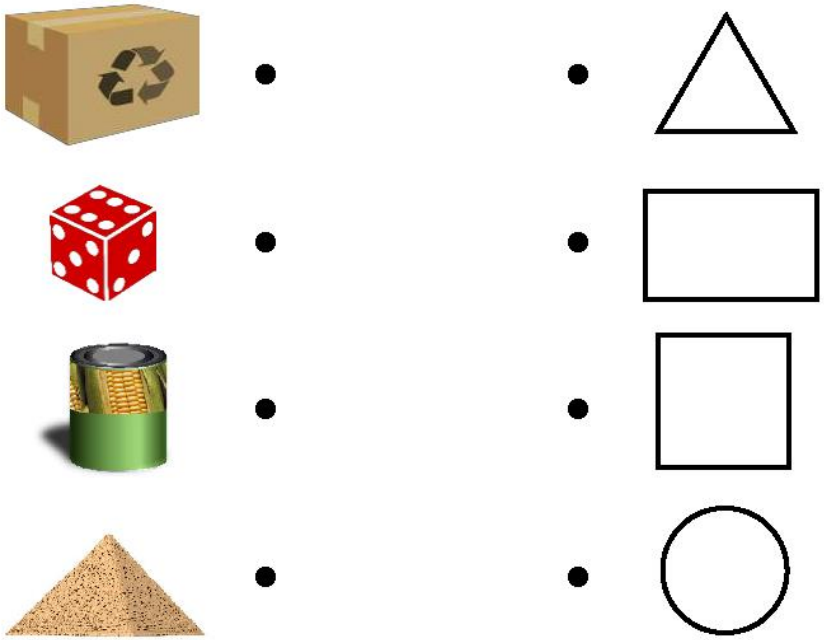

3/ Complète :

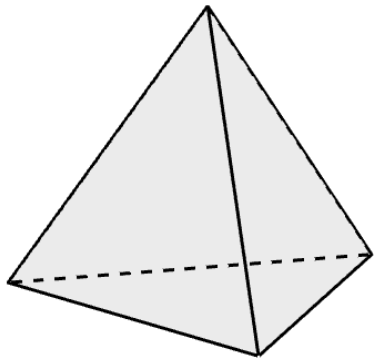

Nom du solide : ……

Nombres de faces : …

Nombre de sommets : …

Nombre d'arêtes: …