Les triangles

Reproduire et tracer des triangles

Date :

1

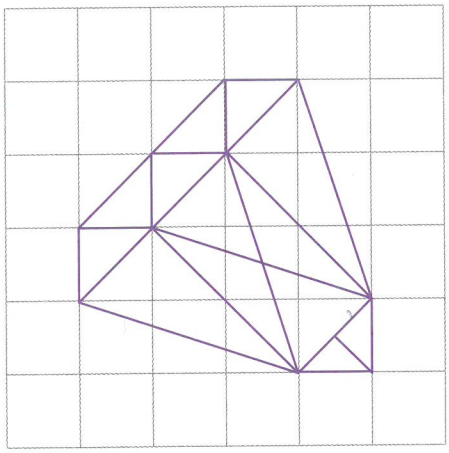

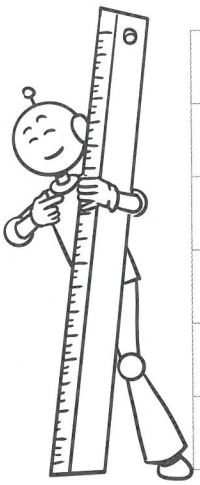

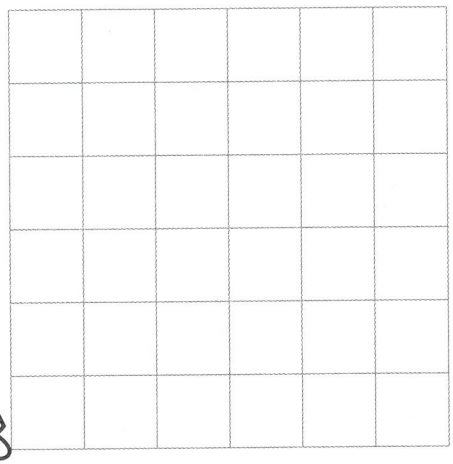

Reproduis la figure suivante.

2 Lis les consignes, puis trace.

a.

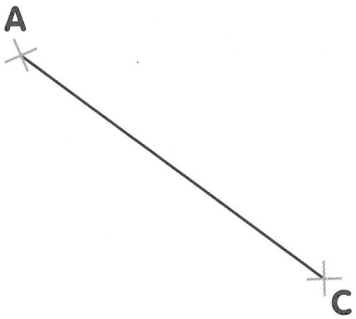

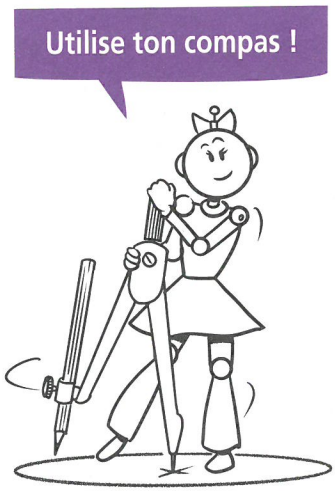

Trace un triangle équilatéral ABC.

b. Trace un triangle isocèle EFG.

E F

c.

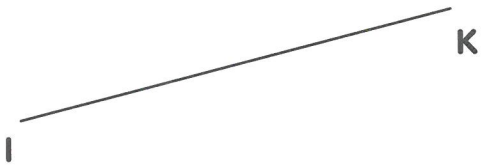

Trace un triangle IJK, rectangle en K.

d. Trace un triangle isocèle XYZ, rectangle en Y.

Z Y