Droites parallèles

Identifier et tracer des droites parallèles.

Date :

1

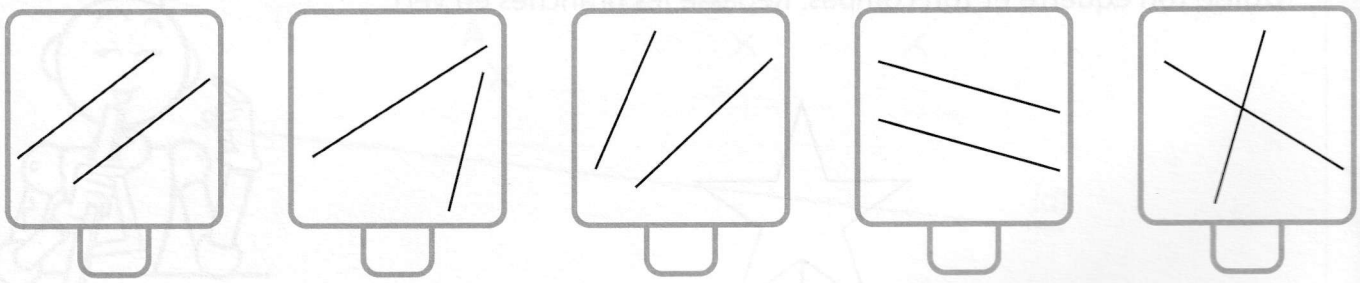

Coche sous les cases si les droites sont parallèles.

2

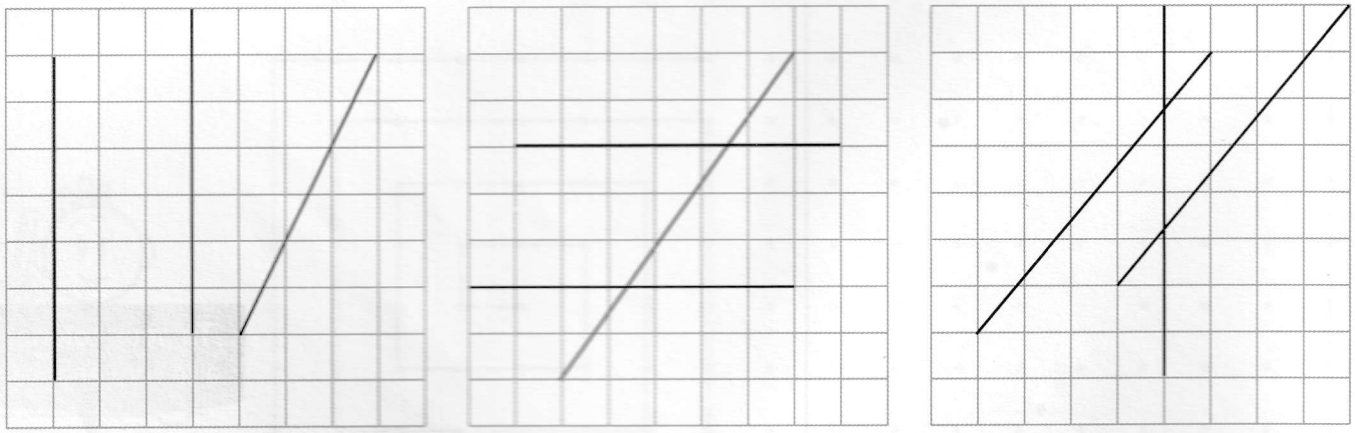

Repasse en rouge les droites parallèles.

3

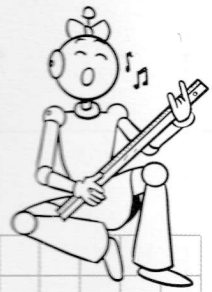

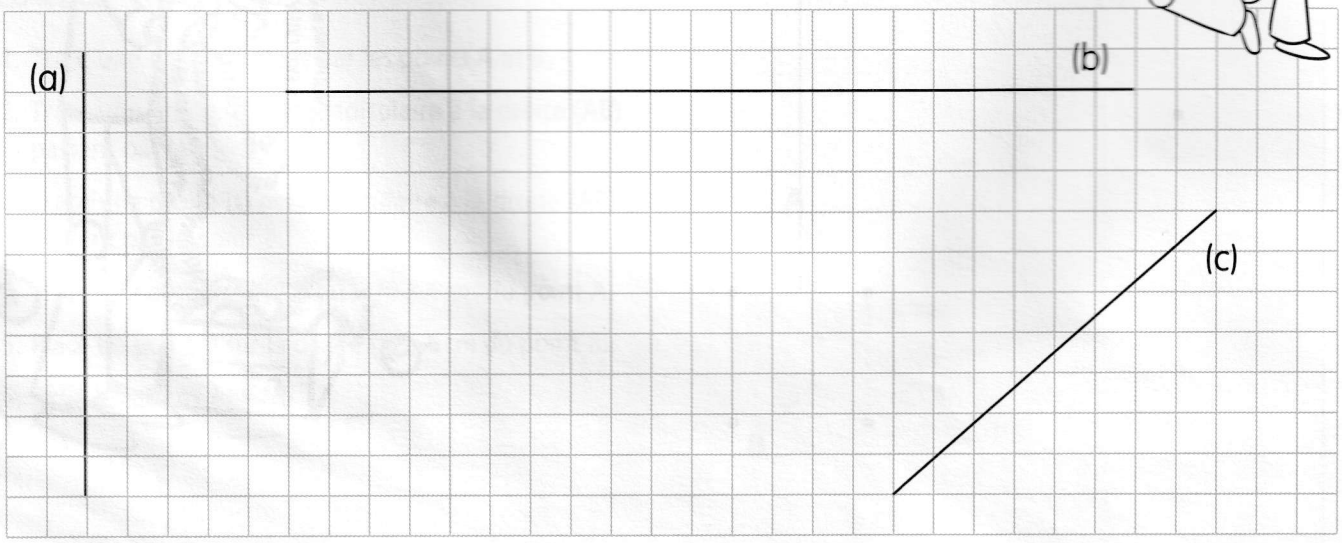

Lis les consignes et trace.

1. Trace une droite parallèle à la droite (a).
2. Trace une droite parallèle à la droite (b).
3. Trace une droite parallèle à la droite (c).