1.

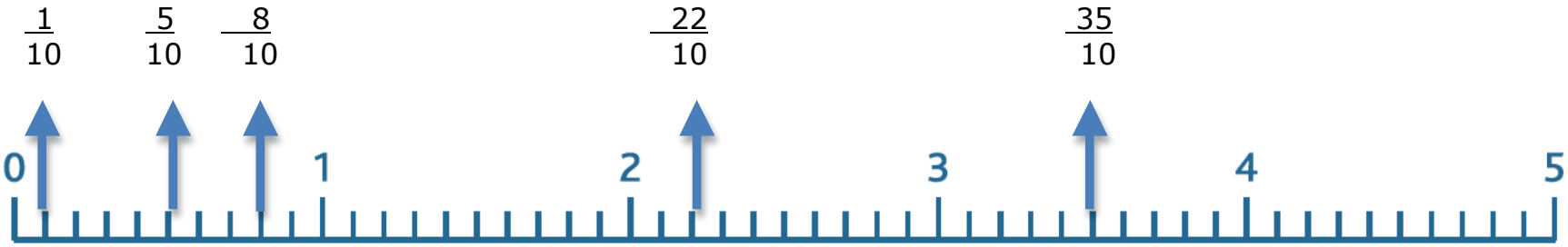

Place les lettres qui correspondent aux fractions sur la droite ci-dessous.

A : $\frac{8}{10}$ B : $\frac{1}{10}$ C : $\frac{22}{10}$ D : $\frac{5}{10}$ E : $\frac{35}{10}$

2. Entoure les fractions qui sont égales à 1.

$\frac{2}{4}$ $\frac{6}{6}$ $\frac{1}{3}$ $\frac{9}{9}$ $\frac{5}{2}$ $\frac{10}{4}$ $\frac{1}{10}$

3.

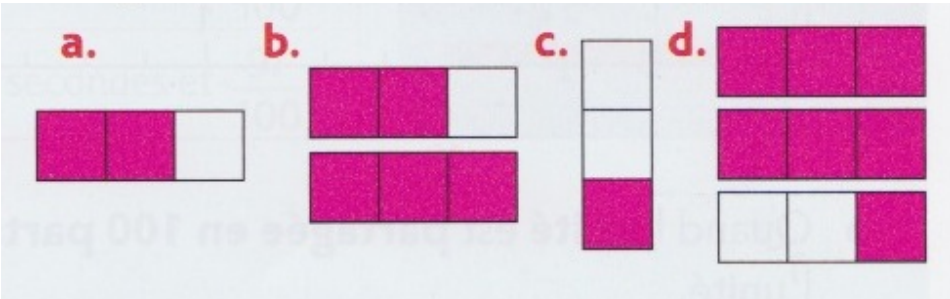

Ecris la fraction qui représente la partie colorée.

a = $\frac{2}{3}$

b = $\frac{5}{3}$

c = $\frac{1}{3}$

d = $\frac{7}{3}$