Mesure de masses – Calculer des masses

1. Quelle est la masse de chaque objet ?

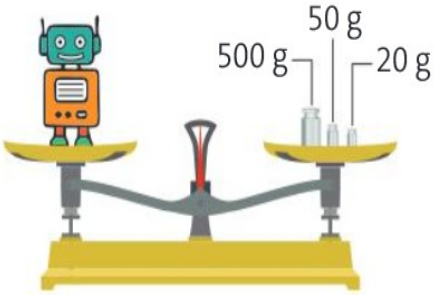

Ce robot pèse .... g.

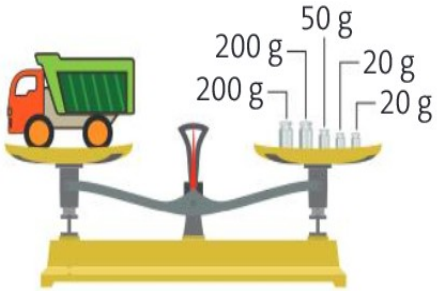

Ce camion pèse .... g.

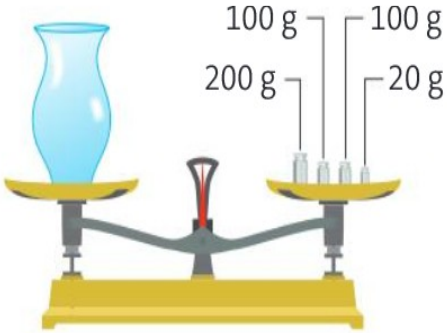

Ce vase pèse .... g.

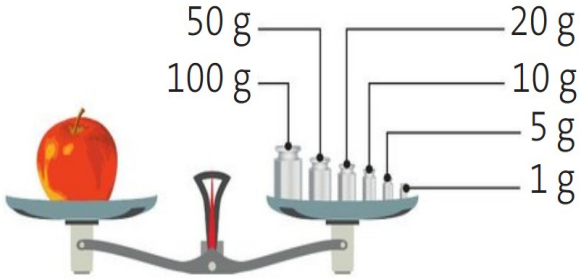

Cette pomme pèse.....

2.

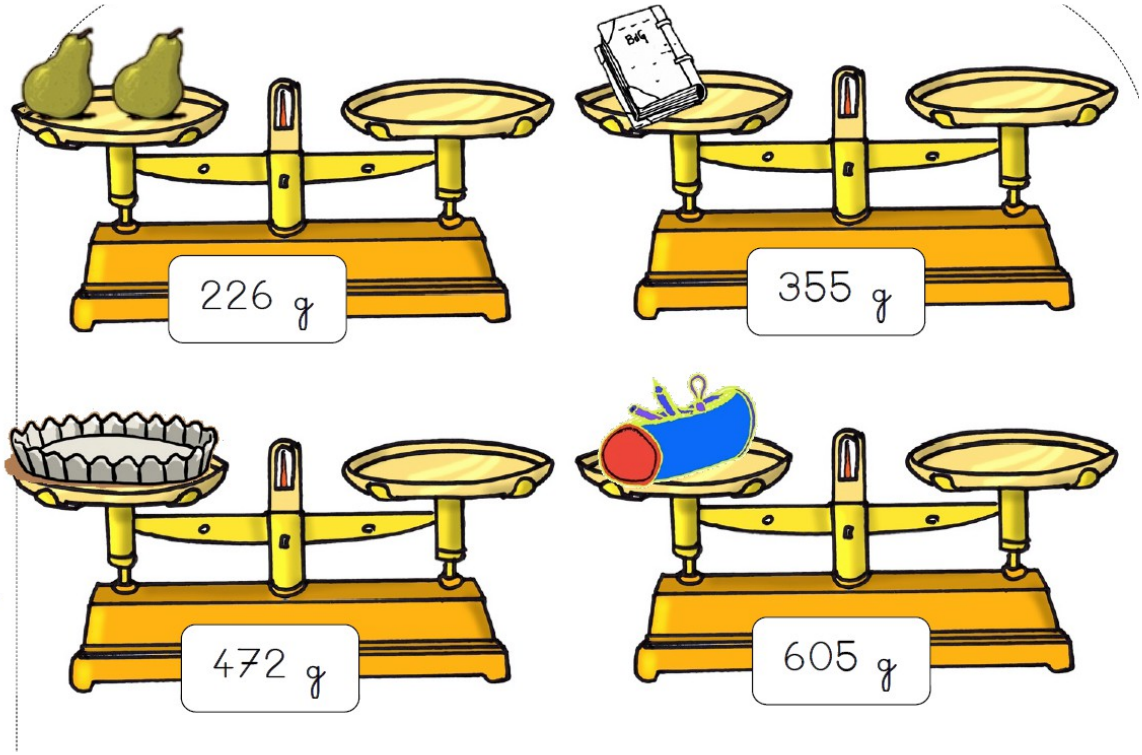

Dessine les masses marquées pour équilibrer le plateau ?

3.

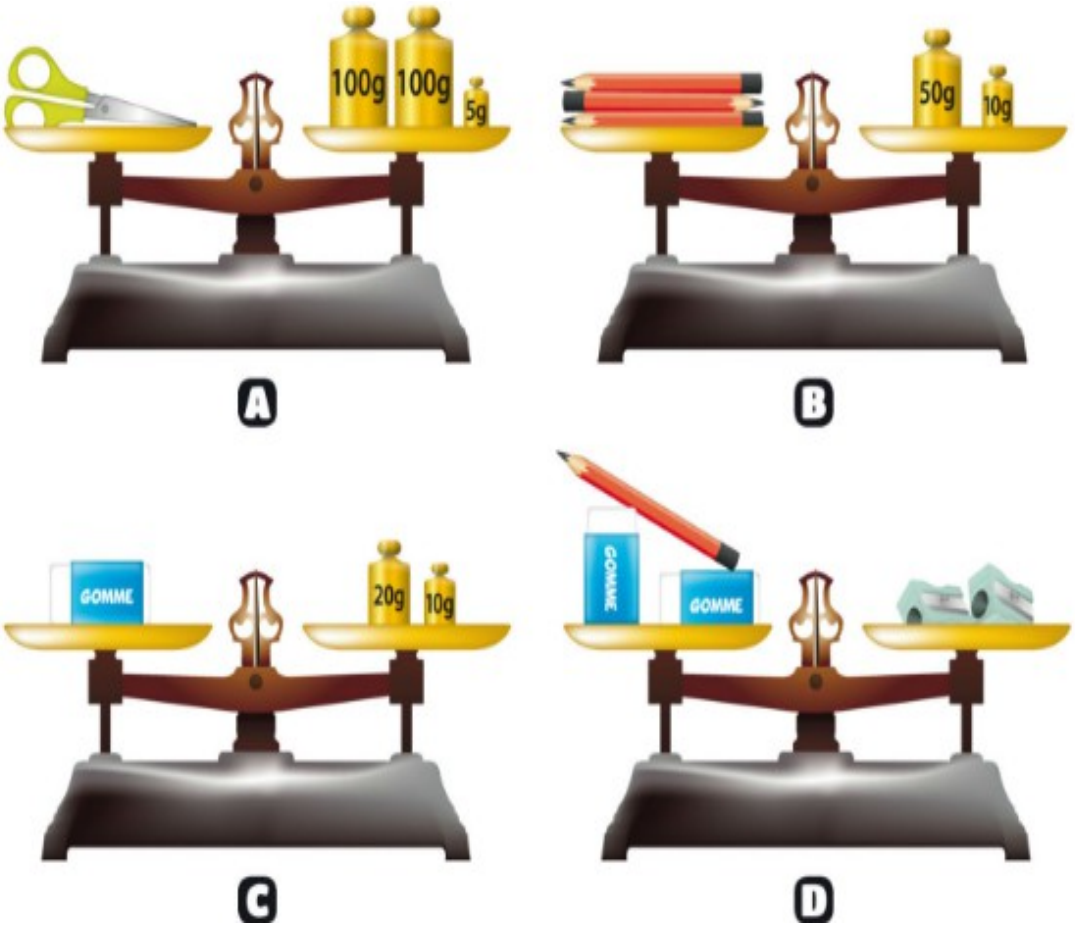

Complète le tableau. (cet exercice est facultatif pour les CE1)

1 paire de ciseaux		... g
3 crayons		... g
1 crayon		... g
1 gomme	GOMME	... g
2 taille-crayons		... g
1 taille-crayon		... g