MATH

poisson

.....

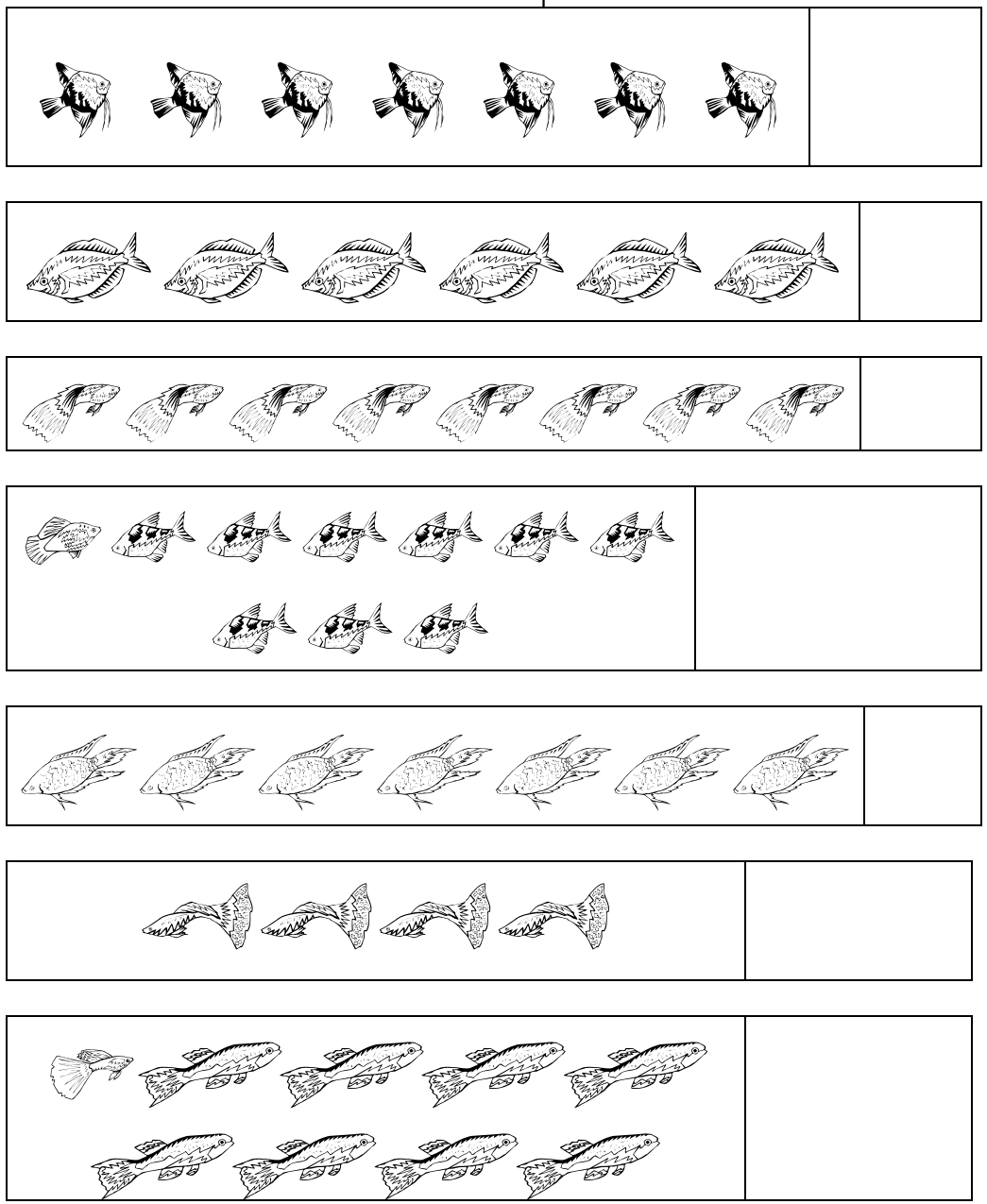

Ecris le nombre qui convient

1 2 3 4 5 6 7 8 9 10

☺ 😐 ☹

Colorie la case où il y a le moins de poissons

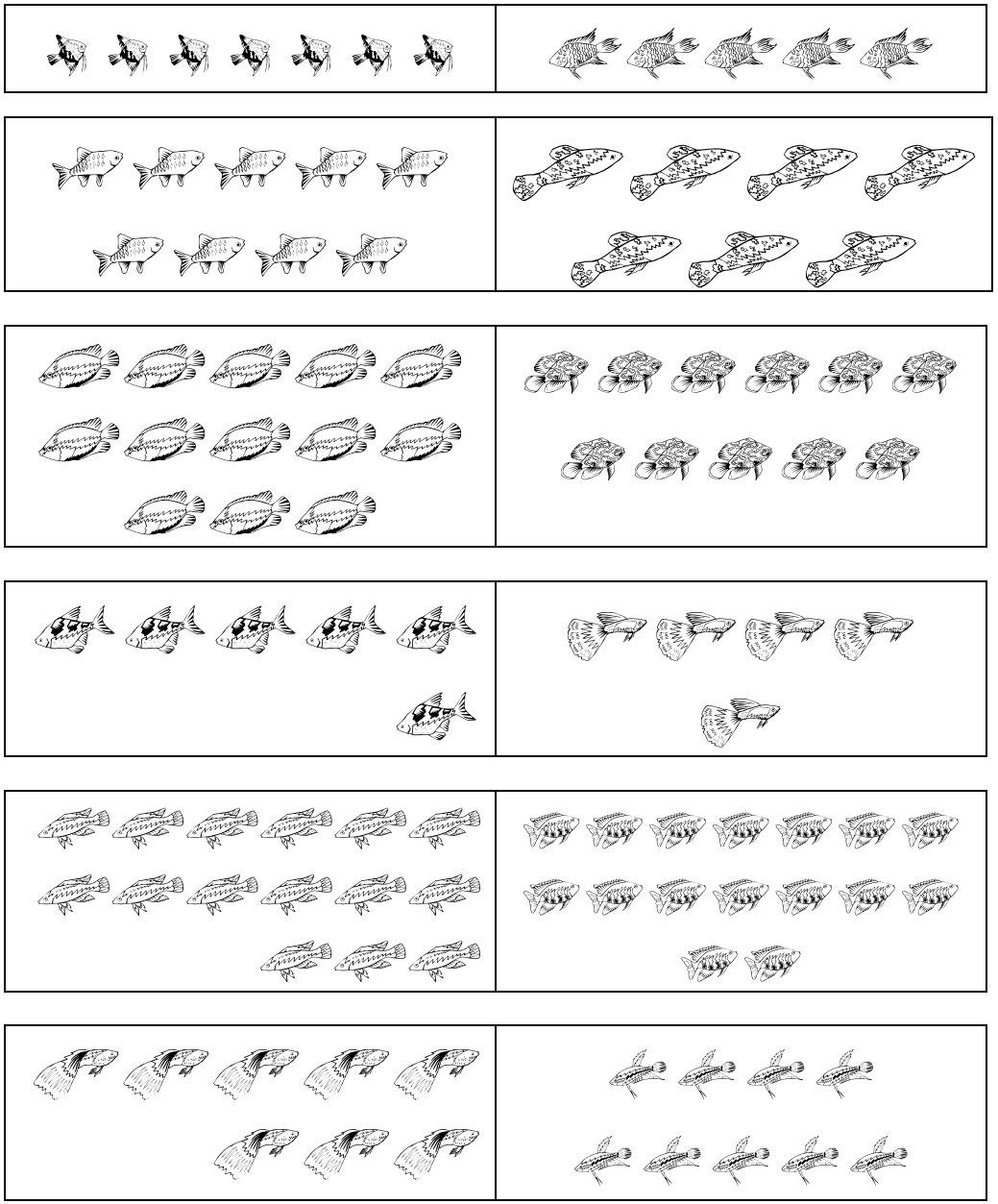

Dessine autant d'hameçons que de poissons

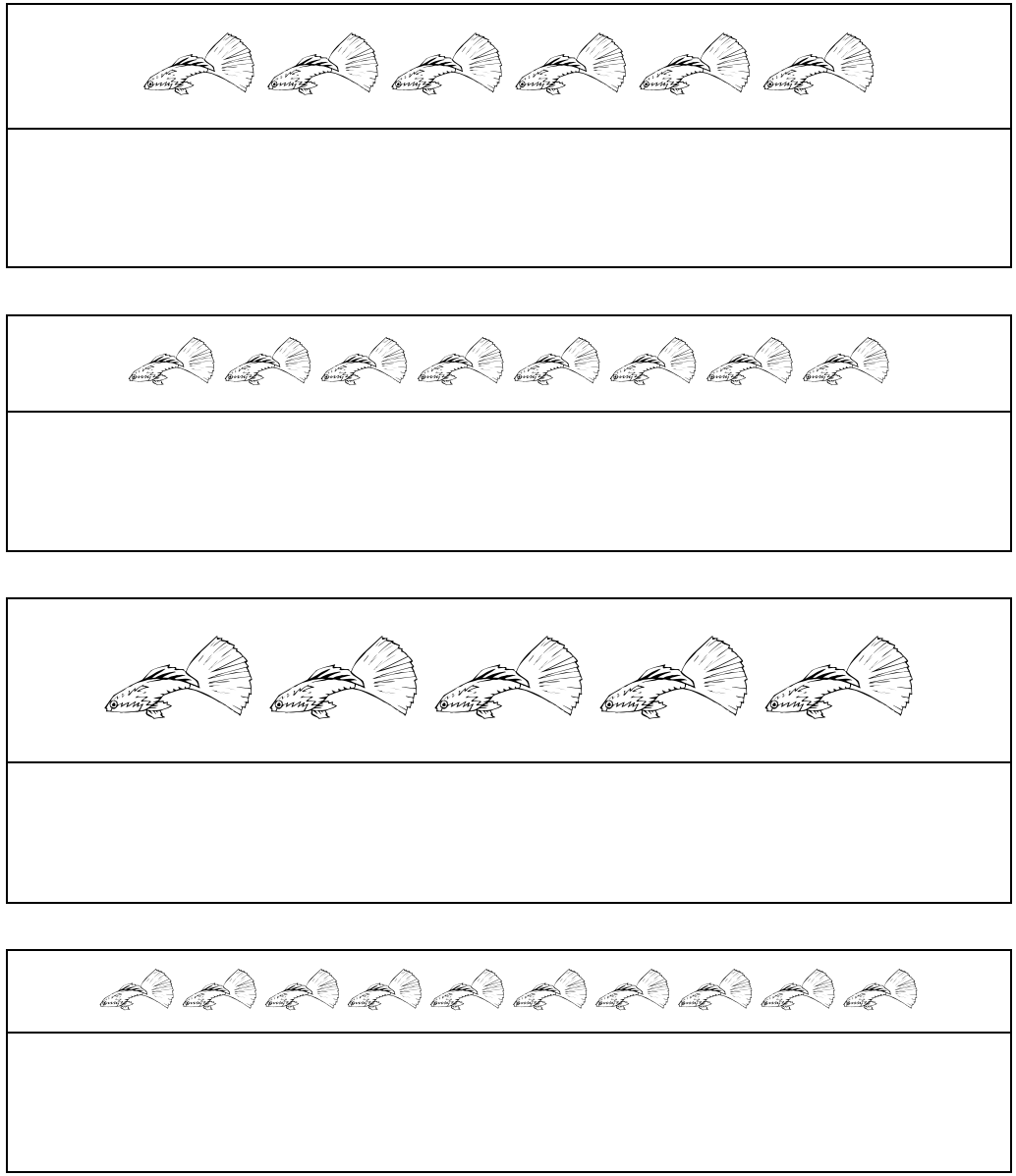

$ Replace au bon endroit

		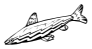		
	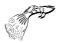			
			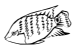	
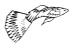				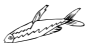

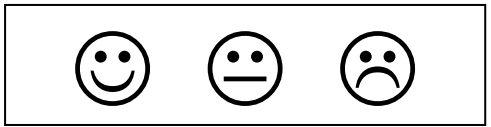

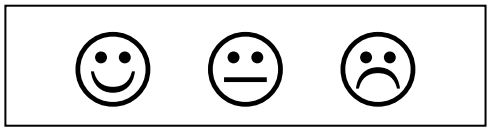

£ colle le nombre d'animaux qui convient

	15
	10
	6
	9
	8
	7

1 2 3 4 5 6 7 8 9 10 11 12 13 14 15

Compte et complète le tableau

1 2 3 4 5 6 7 8 9 10

☺ 😐 ☹

Trace le chemin de la baleine jusqu'à la crevette

B,3 C,3 D,3 D,2 D,1 E,1 F,1

F,2 F,3 F,4 F,5 G,5 G,6

	A	B	C	D	E	F	G
1							
2							
3							
4							
5							
6							
7							
8							

☺ 😐 ☹

% Sudoku

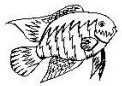		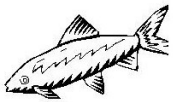	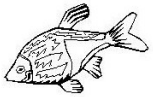
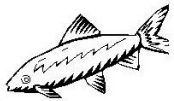			
			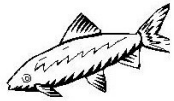
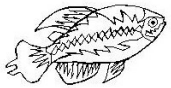		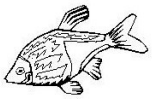	

☺ 😐 ☹

§ Sudoku

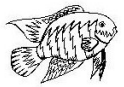		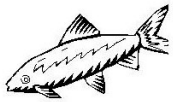	
			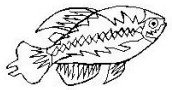
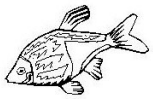			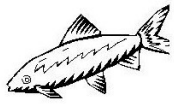
	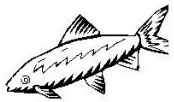		

☺ 😐 ☹

$

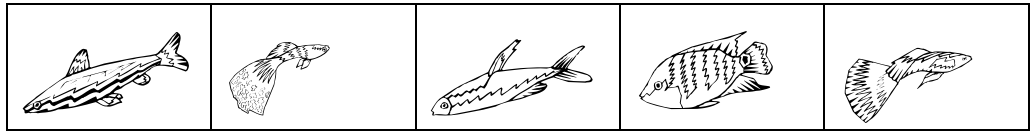

£

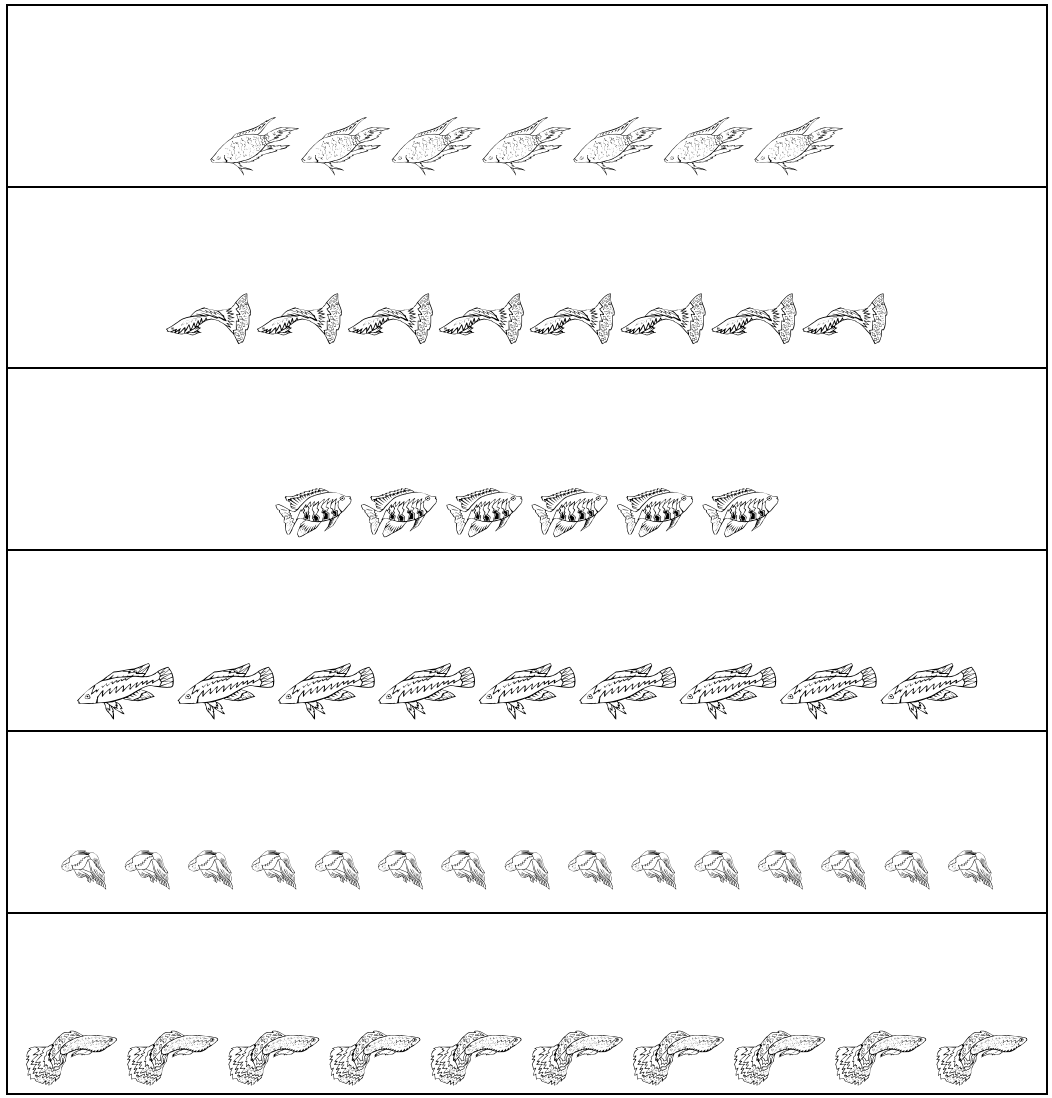

%

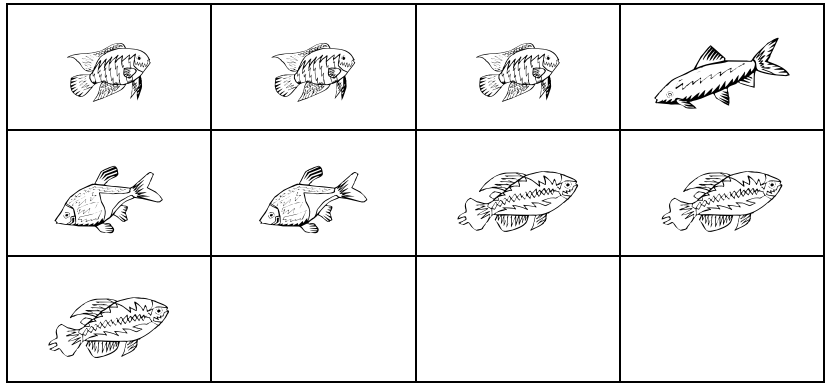

§

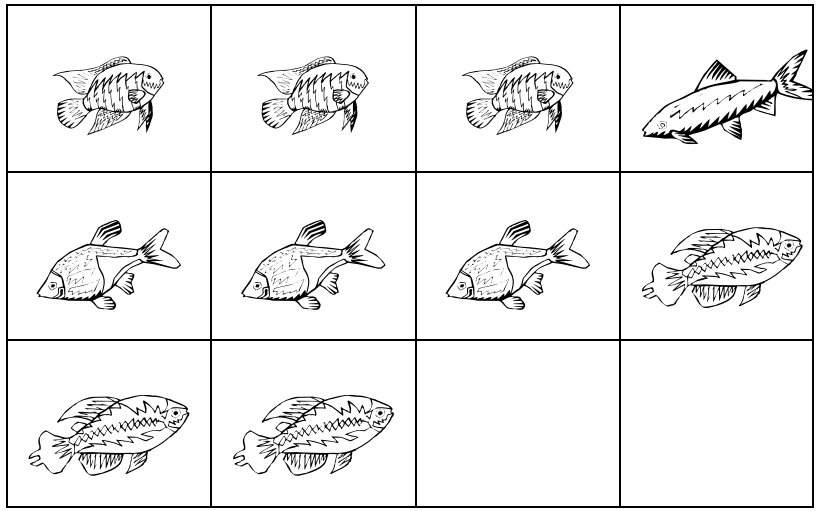