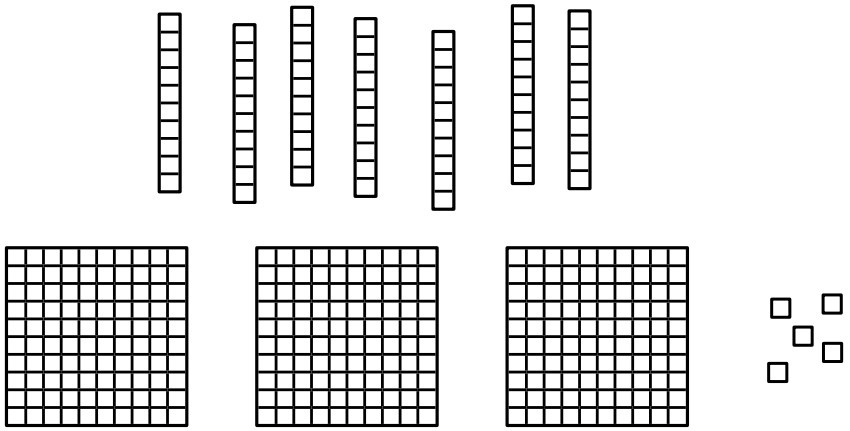

Il y a ..... centaines, ... dizaines et ..... unités.

.....

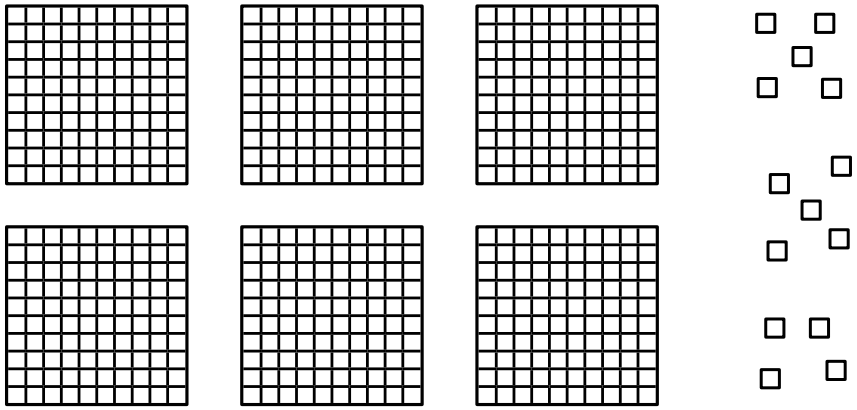

Il y a ..... centaines, ... dizaine et ..... unités.

.....

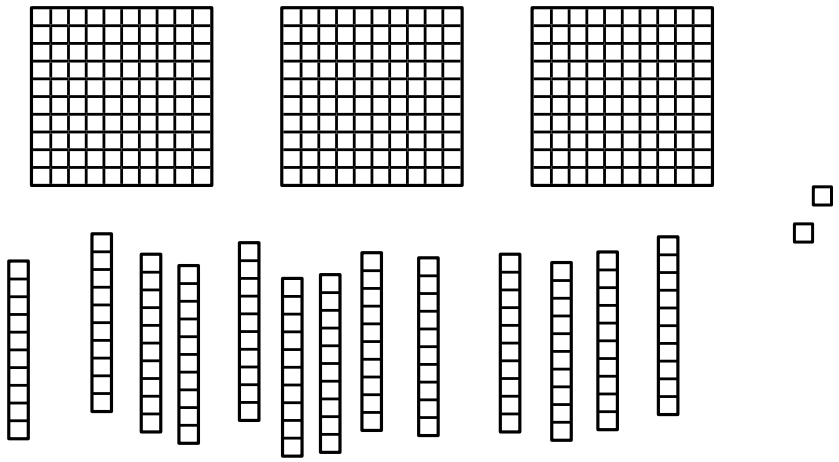

Il y a ..... centaines, ... dizaines et ..... unités.

.....

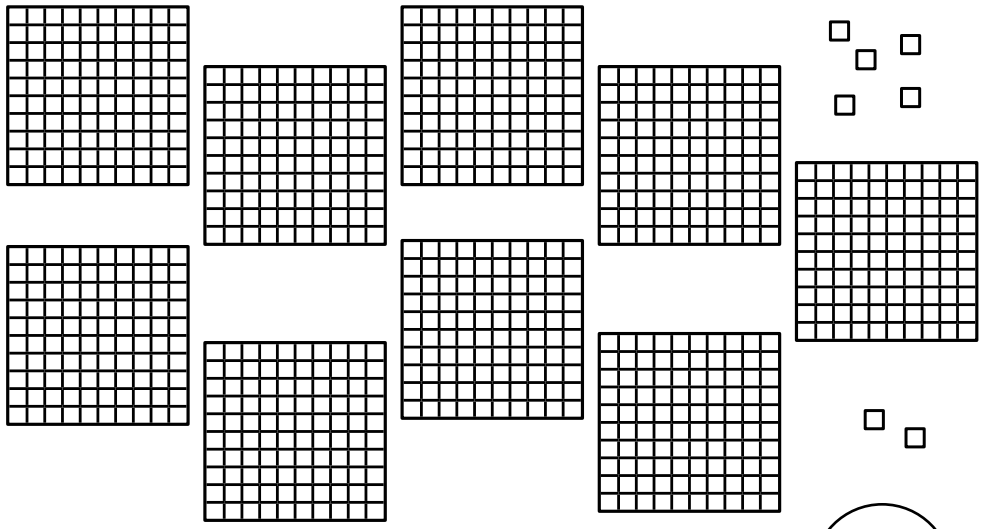

Il y a ..... centaines, ... dizaine et ..... unités.

.....

Exercice 1 – Complète la phrase et écris le nombre qui correspond.

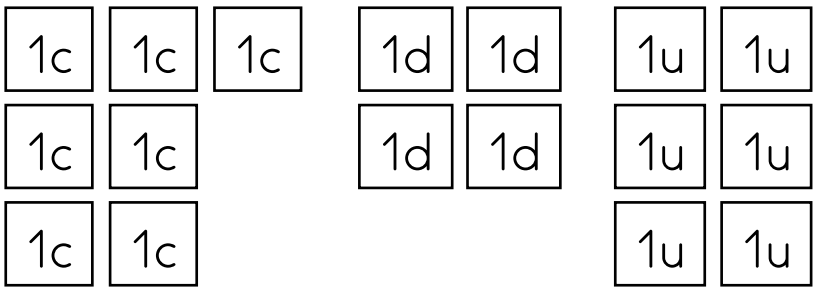

Il y a ..... centaines, ... dizaines et ..... unités. .....

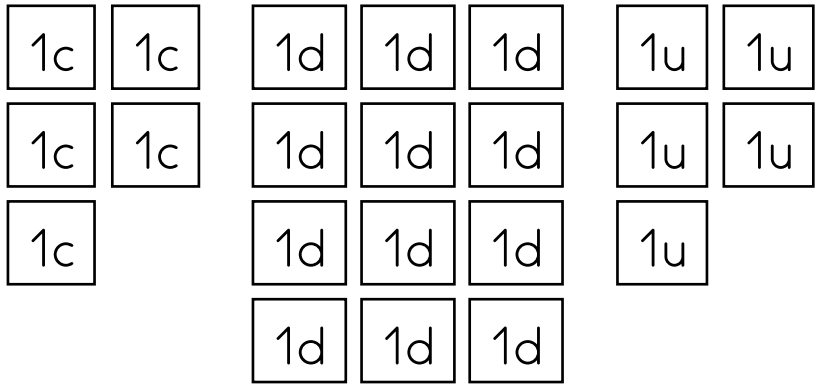

Il y a ..... centaines, ... dizaines et ..... unités. .....

Exercice 2

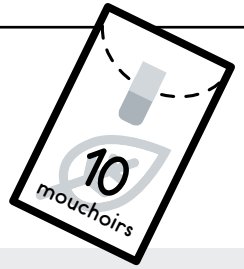

La directrice d'une école veut commander 500 mouchoirs.
Combien de paquets de 10 mouchoirs doit-elle acheter?

Exercice 3

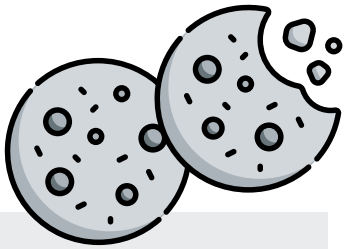

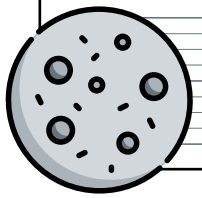

Un pâtissier a fabriqué 539 biscuits.
Il veut les vendre par sachets de 10.
Combien de sachets le pâtissier peut-il préparer?

1c	1d	1d	1u
1c	1d	1d	1u
1c	1d	1u	1u