1

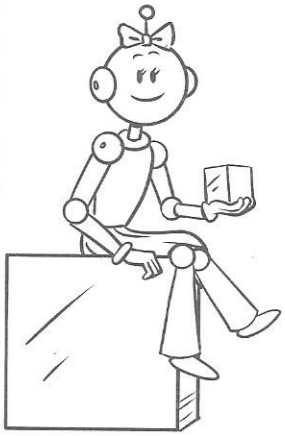

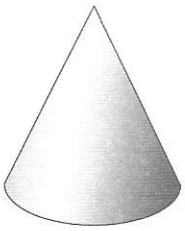

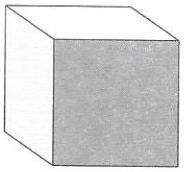

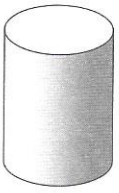

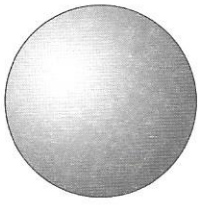

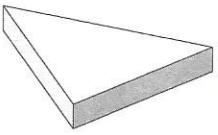

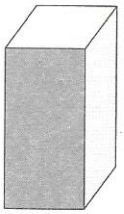

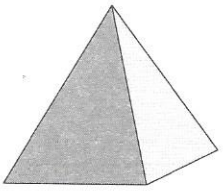

Observe et nomme ces différents solides.

.....

.....

.....

.....

.....

.....

.....

2 Observe ces polyèdres et complète le tableau.

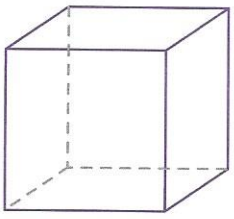

A

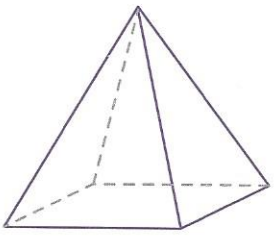

B

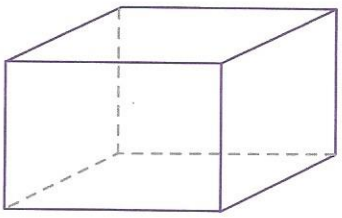

C

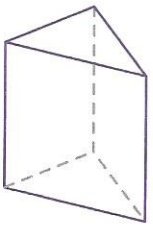

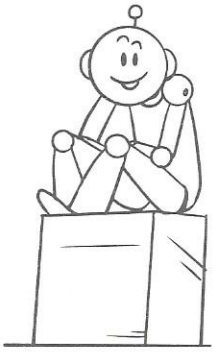

D

	Nom du polyèdre	Nombre de faces	Forme des faces	Nombre de sommets	Nombre d'arêtes
A					
B					
C					
D					