CE2

- Reconnaître, décrire et nommer les figures et solides usuels

Géométrie

Nom : .....

Date : .....

Evaluation

Reconnaître et décrire des solides

A	RF	RR	NA

1

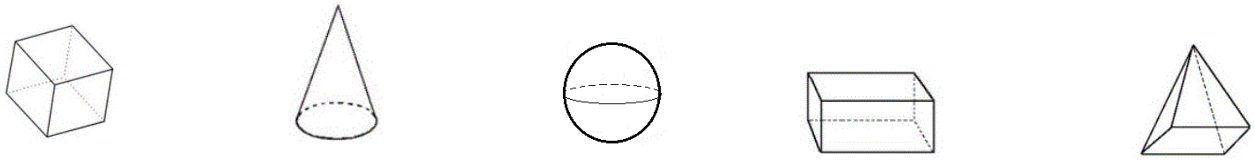

Nomme les solides suivant :

....

2

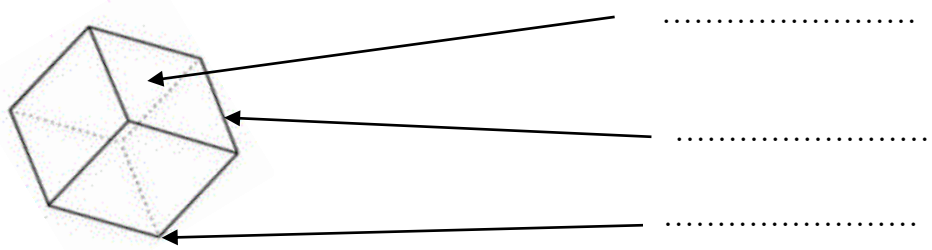

Complète la légende.

.....

.....

.....

3

Solide	Nombre de faces	Nombre de sommets	Nombre d'arêtes
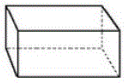 pavé	.....	.....	.....
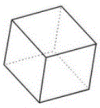 cube	.....	.....	.....
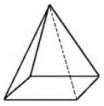 pyramide	.....	.....	.....
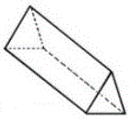 prisme	.....	.....	.....
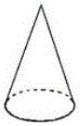 cône	.....	.....	.....