Cm1

Nom : .....

Date : .....

- Reconnaître, décrire et nommer les figures et solides usuels

Géométrie

Evaluation

Reconnaître et décrire des solides

A	RF	RR	NA

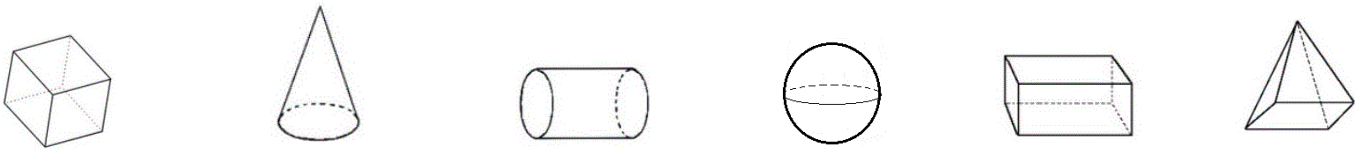

1 Nomme les solides suivants

.....

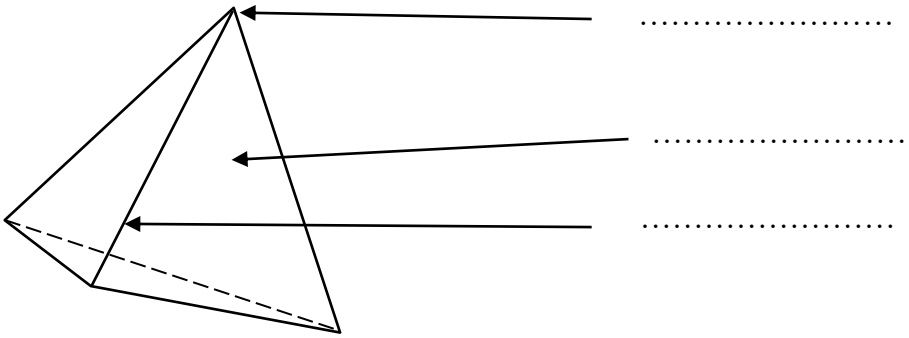

2 Complète la légende

.....

.....

.....

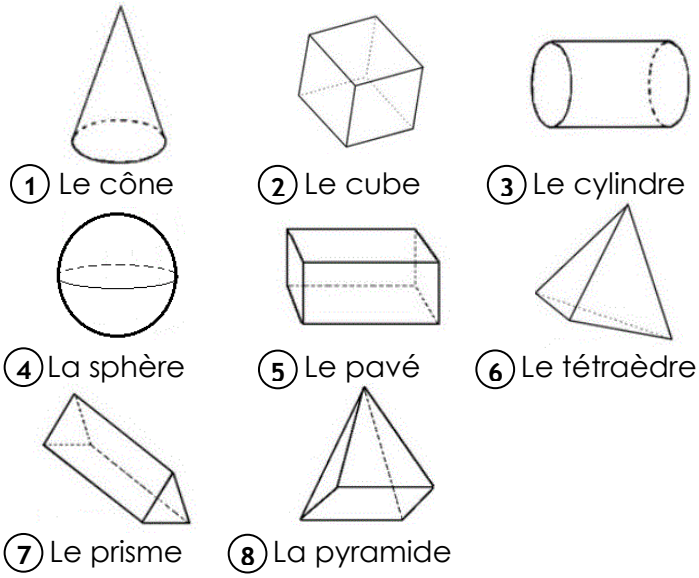

3 Classe ces solides en deux groupes

Les polyèdres :

.....

.....

Les non polyèdres :

.....

.....

4 **Complète le tableau**

Solide	Nombre de faces	Nombre de sommets	Nombre d'arêtes
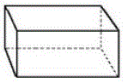 pavé	……	……	……
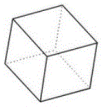 cube	……	……	……
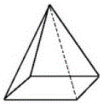 pyramide	……	……	……
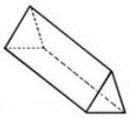 prisme	……	……	……
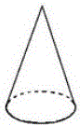 cône	……	……	……