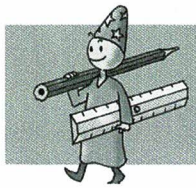

Géométrie

L'angle droit

1

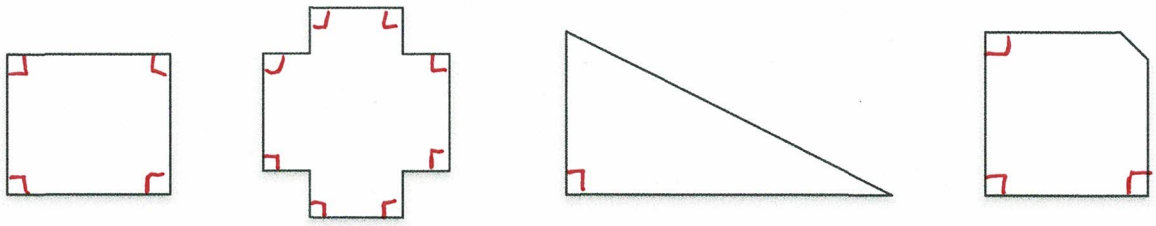

Pour chaque forme entoure les angles droits:

2

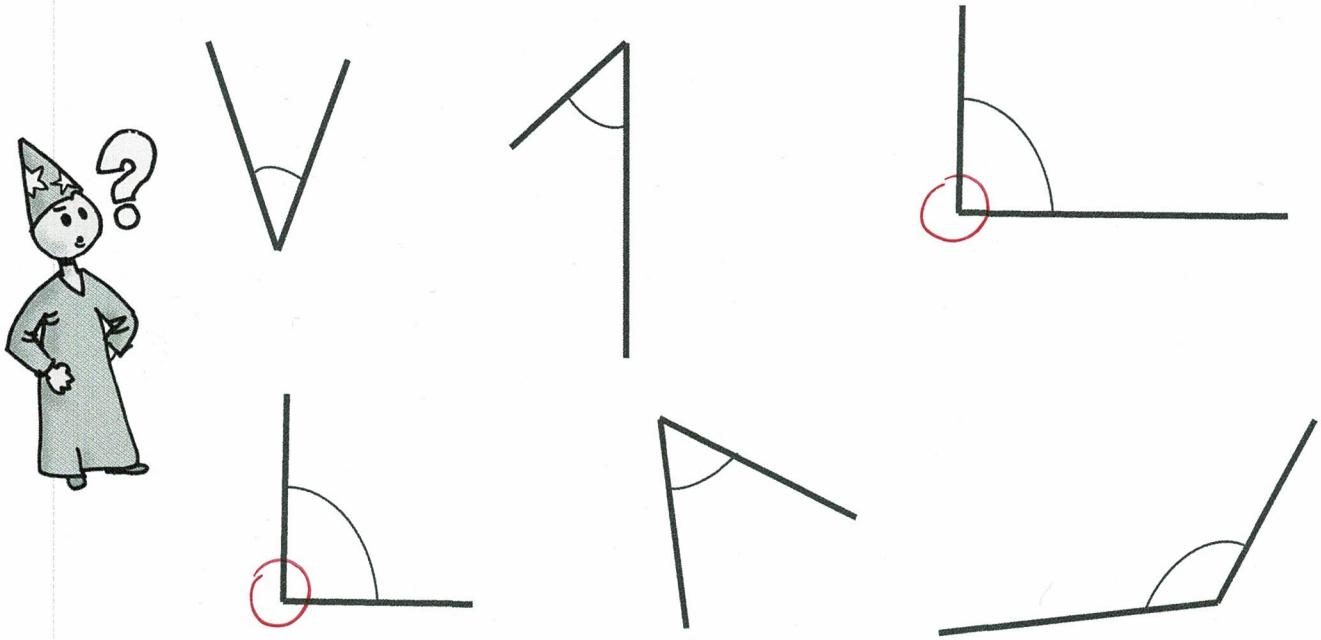

Entoure seulement les angles droits:

3

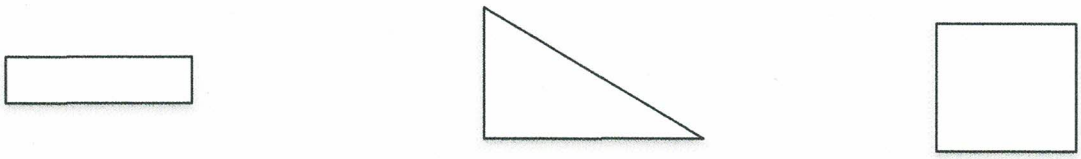

Indique combien il y a d'angles droits:

4 _____ 1 _____ 4 _____

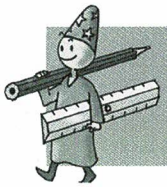

Géométrie

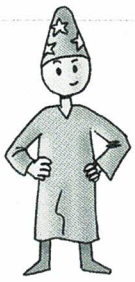

Les côtés

1 Pour chaque forme indique le nombre de côté.

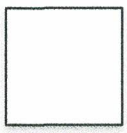

4

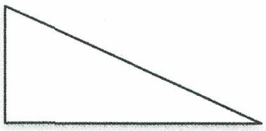

3

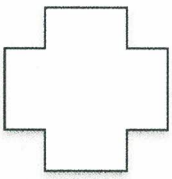

12

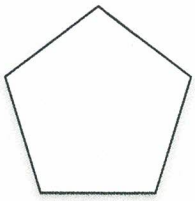

5

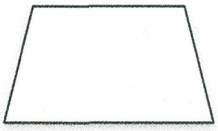

4

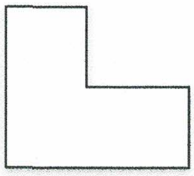

6

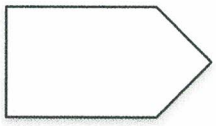

5

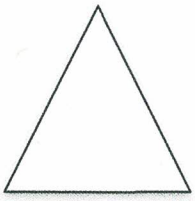

3

2

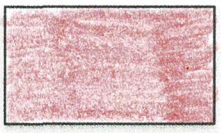

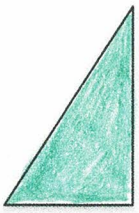

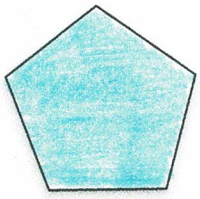

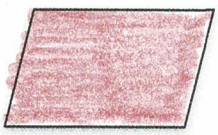

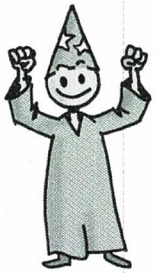

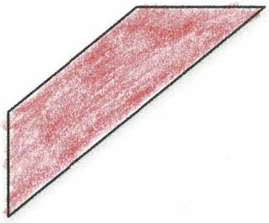

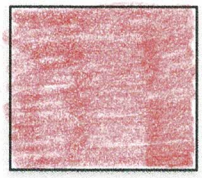

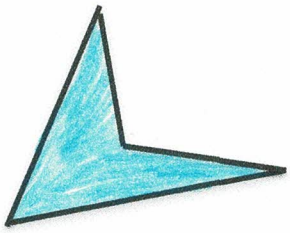

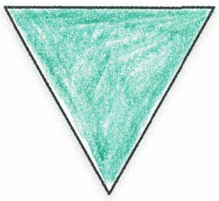

Colorie les formes qui ont trois côtés en vert, quatre côtés en rouge et cinq côtés en bleu:

BOUT DE GOMME

3 Classe les formes dans le tableau :

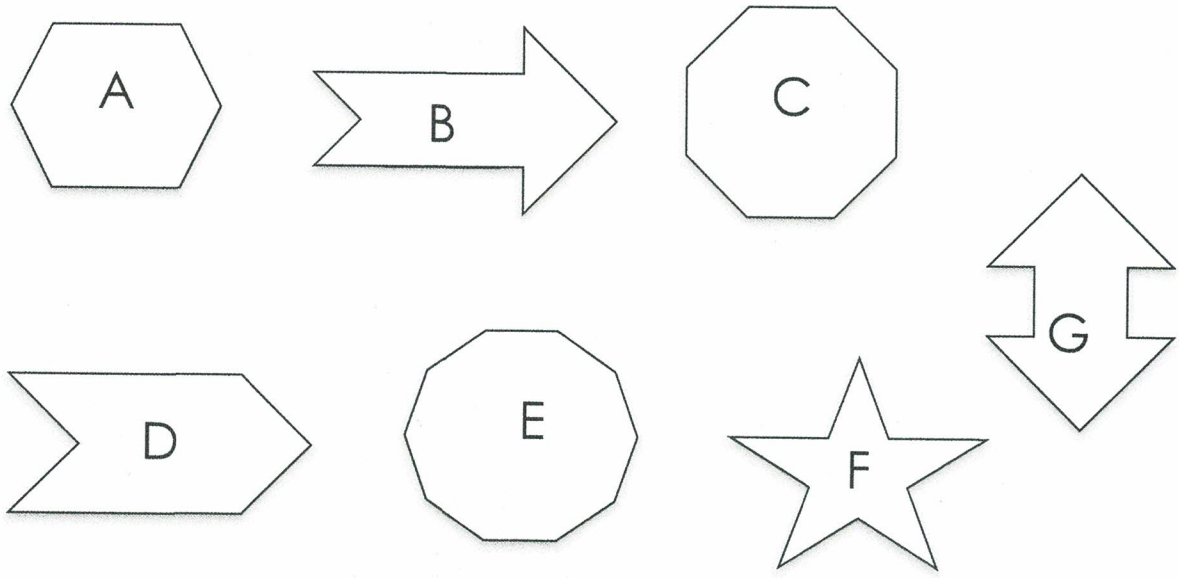

Six côtés	huit côtés	dix côtés
A - D	B - C -	E_ F _G

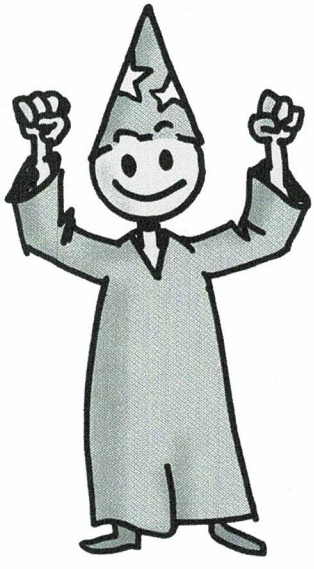

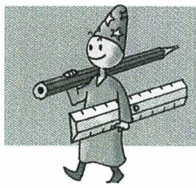

Géométrie

Le carré et le rectangle

1

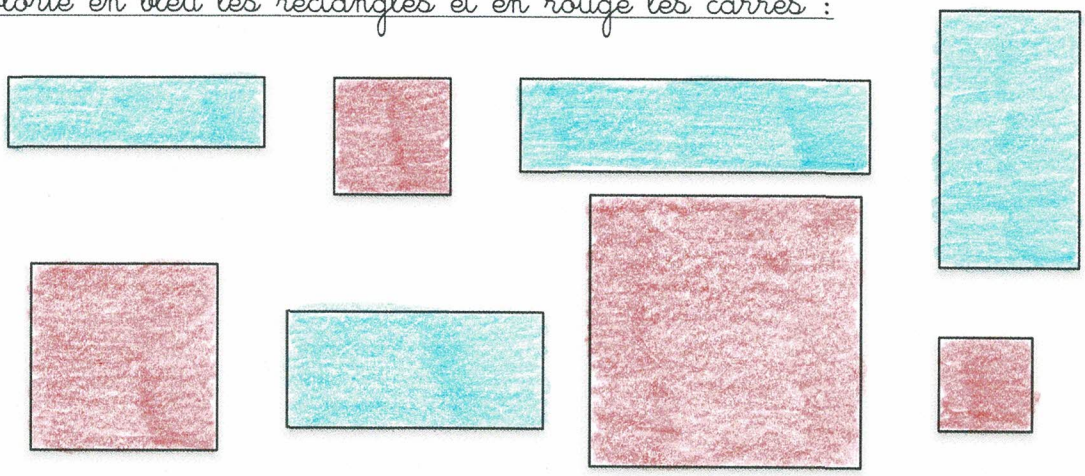

Colorie en bleu les rectangles et en rouge les carrés :

2

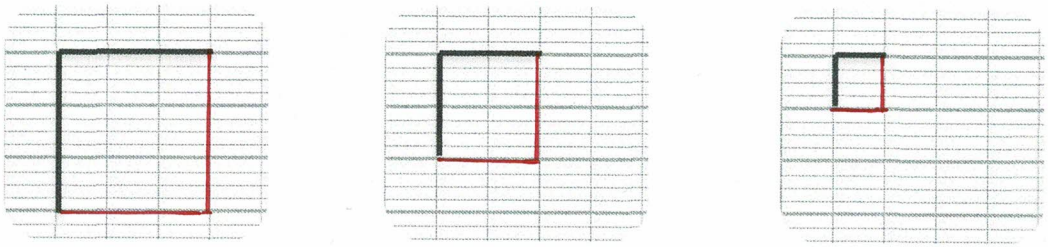

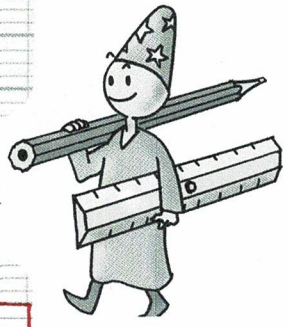

Complète la forme avec ta règle pour réaliser un carré :

3

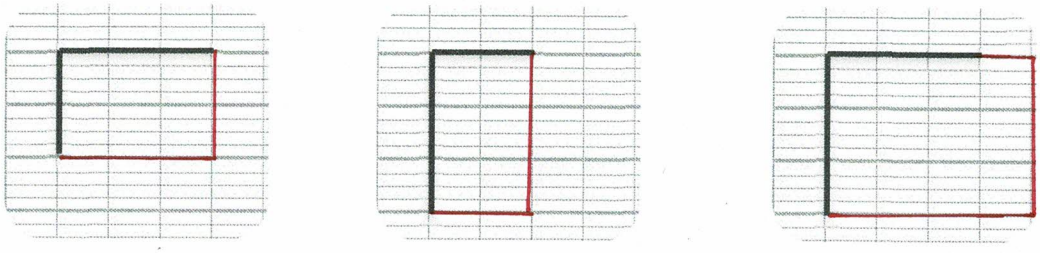

Complète la forme avec ta règle pour réaliser un rectangle :

4

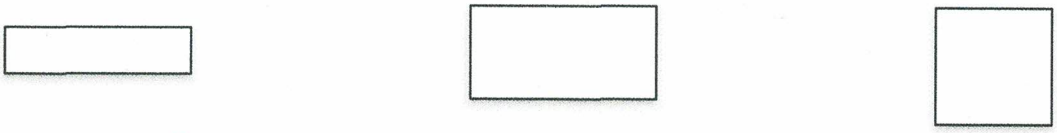

Ecris s'il s'agit d'un carré ou d'un rectangle:

rectangle — rectangle — carré