Relier la multiplication au bon dessin (à la règle)

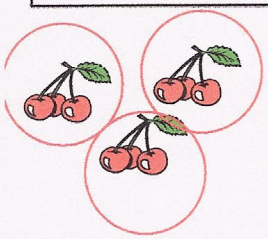

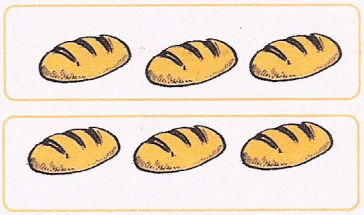

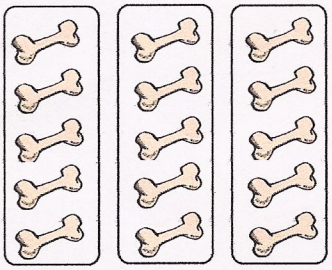

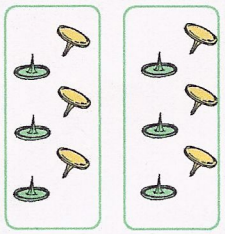

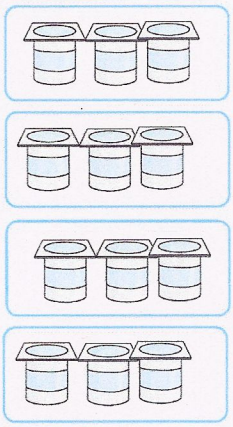

2 X 6

4 X 3

3 X 3

3 X 5

2 X 3

Ecrire la bonne multiplication par rapport au dessin

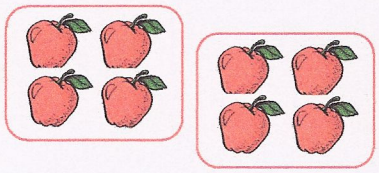

= .... X .....=.....

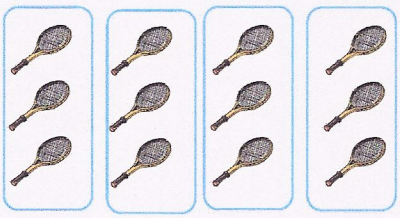

= .... X .....=.....

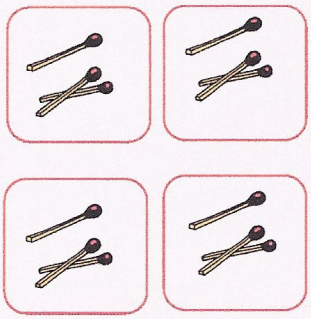

= .... X .....=.....

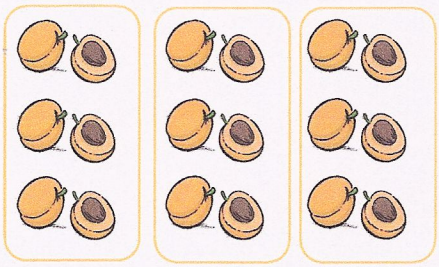

= .... X .....=.....

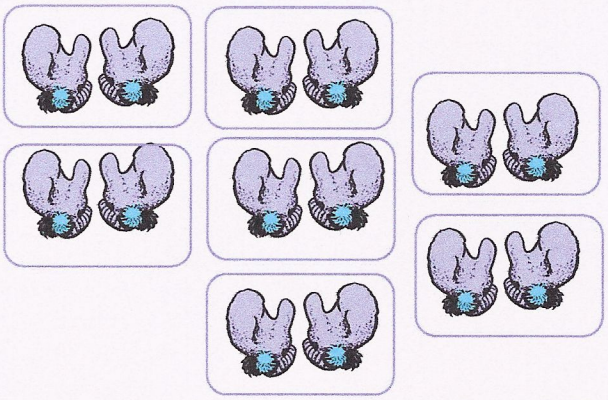

= .... X .....=.....

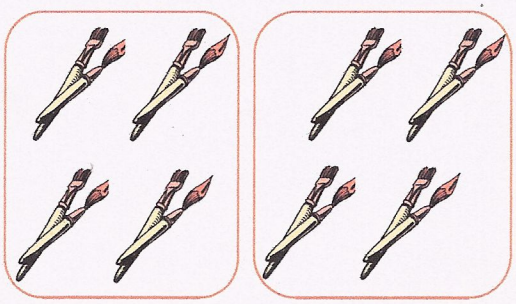

= .... X .....=.....